Creating Clocks Name:

Draw the hour and minute hand on the clock so it represents the time shown.

1)

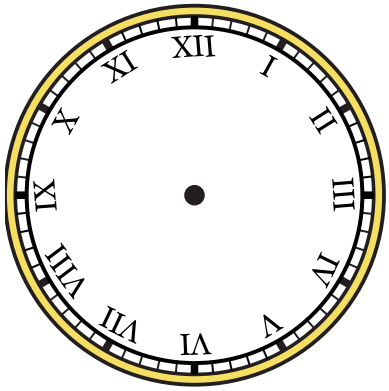

12:40

2) 8:30

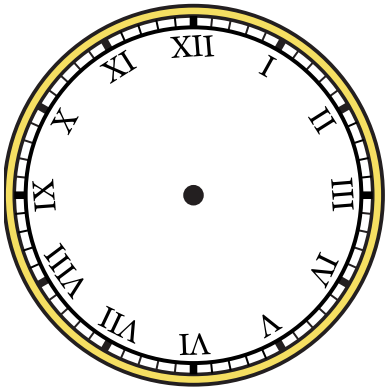

3) 7:50

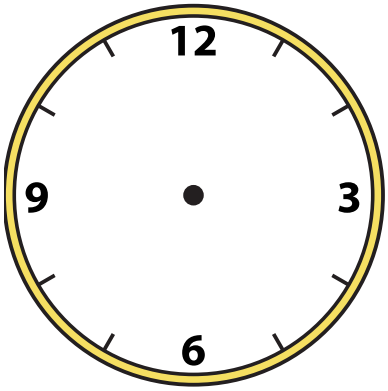

4)

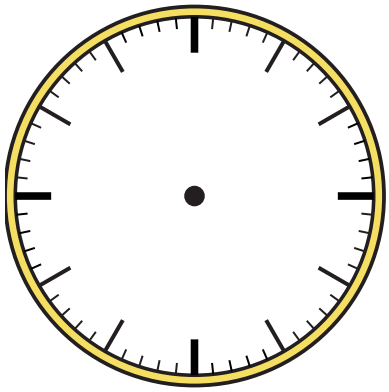

12:45

5)

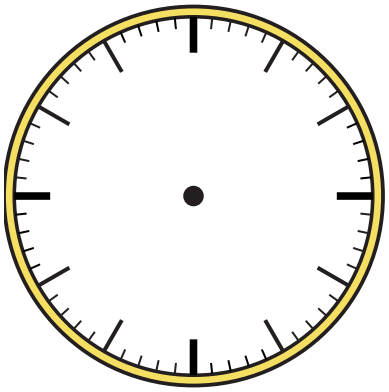

12:35

6) 7:00

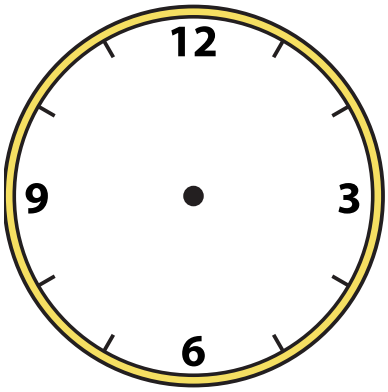

7) 8:35

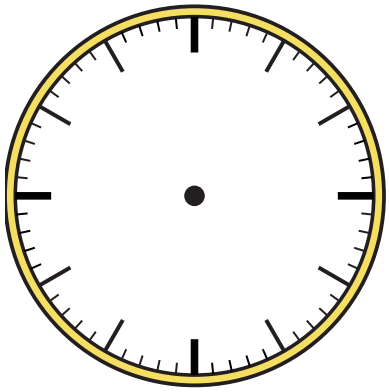

8) 7:35

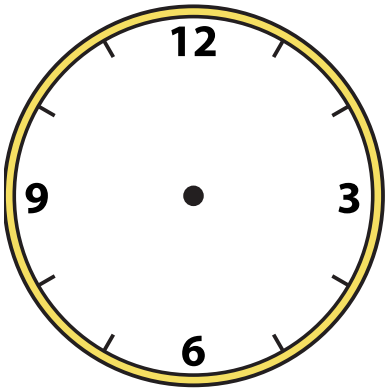

9) 7:15

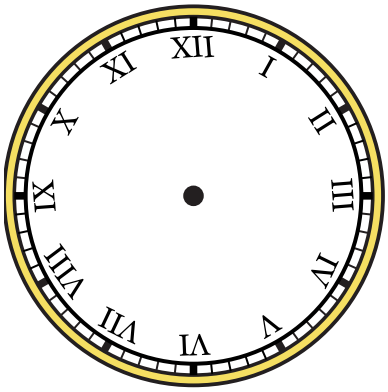

Creating Clocks Name: **Answer Key**

Draw the hour and minute hand on the clock so it represents the time shown.

1)

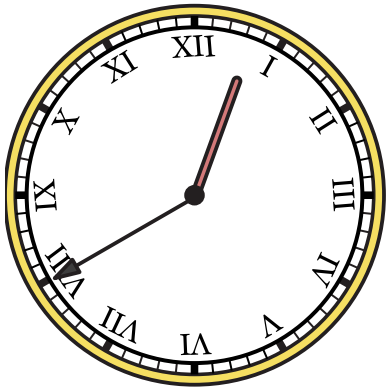

12:40

2) 8:30

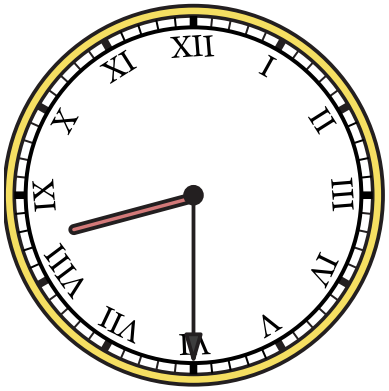

3) 7:50

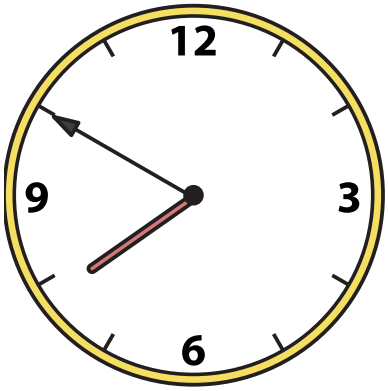

4)

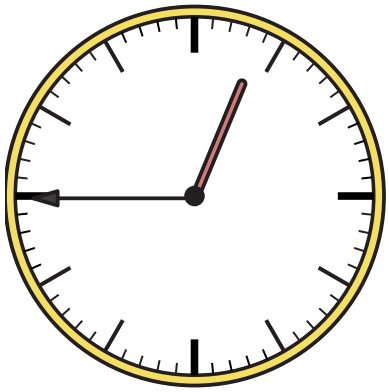

12:45

5)

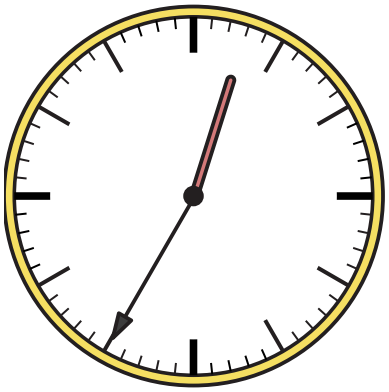

12:35

6) 7:00

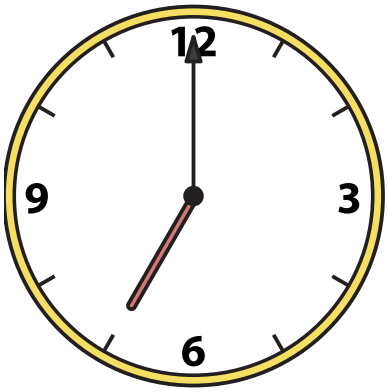

7) 8:35

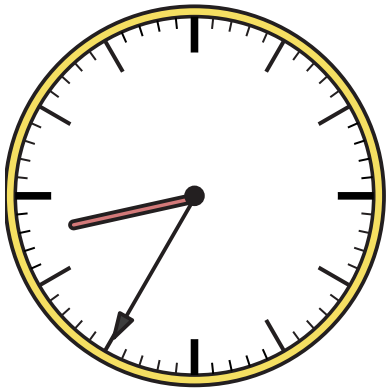

8) 7:35

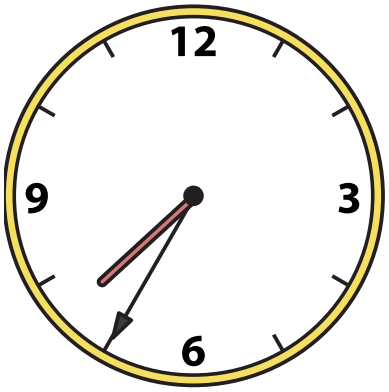

9) 7:15

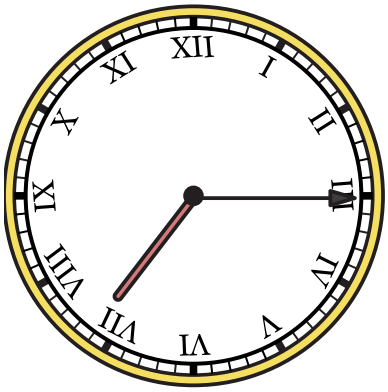

1-9	89	78	67	56	44	33	22	11	0