Creating Clocks Name:

Draw the hour and minute hand on the clock so it represents the time shown.

1)

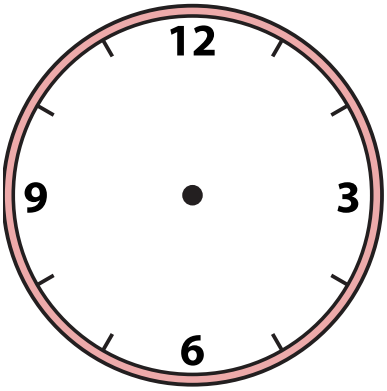

10:50

2)

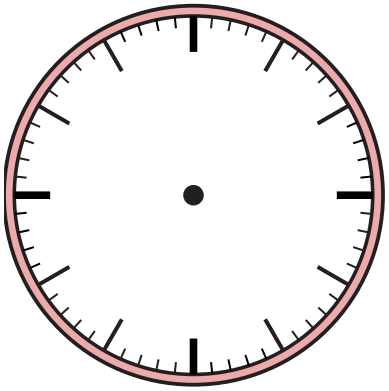

10:25

3)

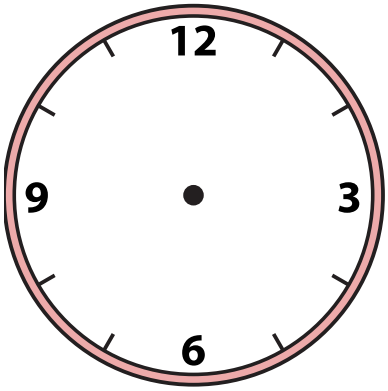

11:12

4) 3:39

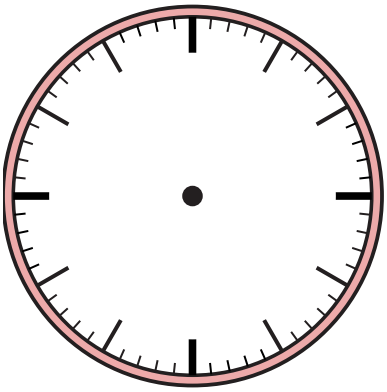

5) 3:54

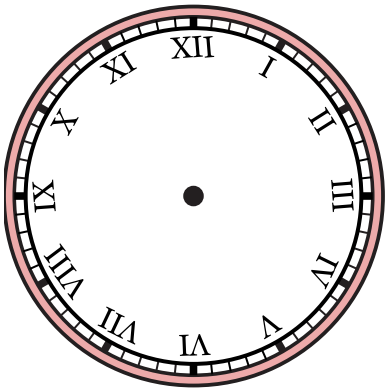

6) 9:04

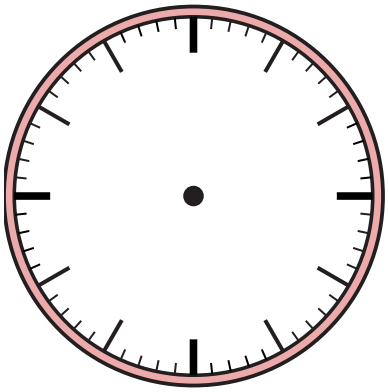

7) 6:18

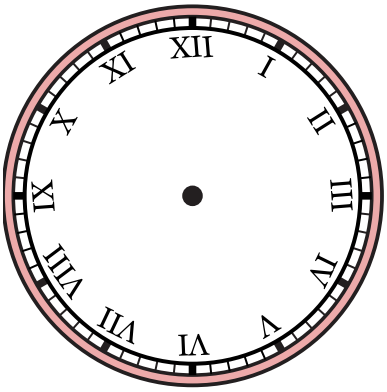

8) 1:10

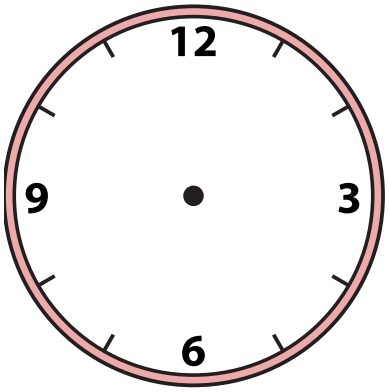

9)

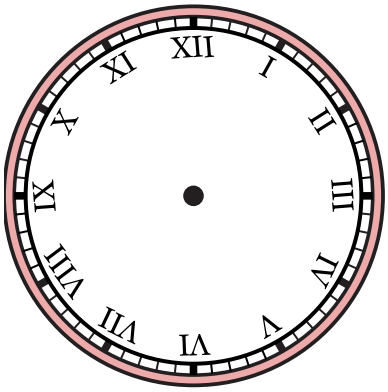

12:30

Creating Clocks Name: **Answer Key**

Draw the hour and minute hand on the clock so it represents the time shown.

1)

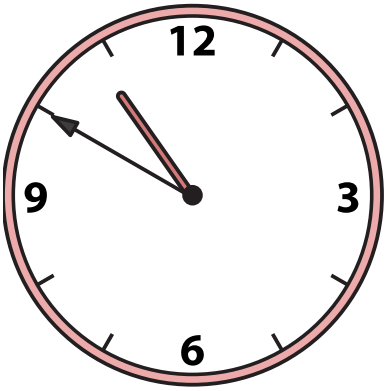

10:50

2)

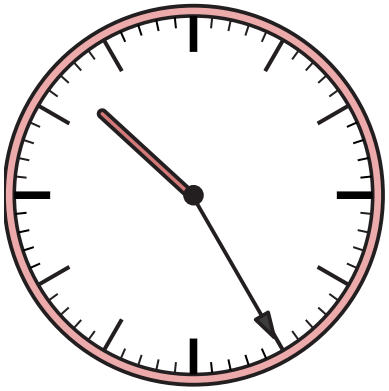

10:25

3)

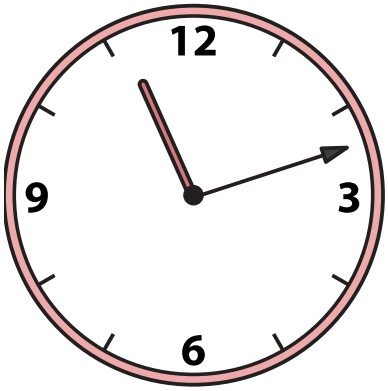

11:12

4) 3:39

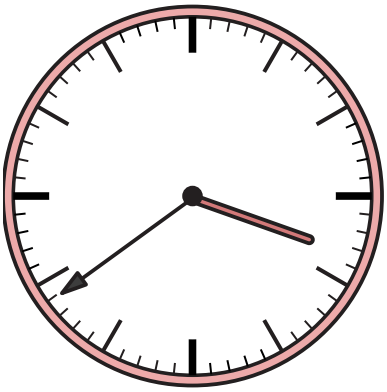

5) 3:54

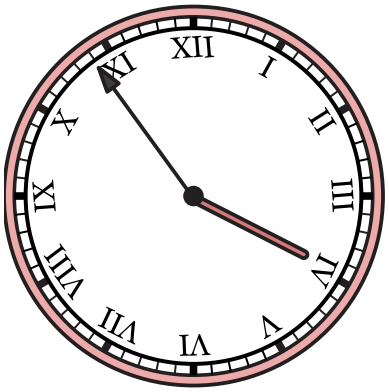

6) 9:04

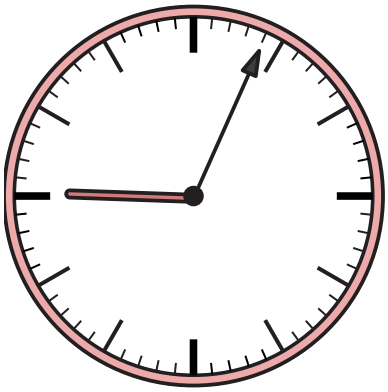

7) 6:18

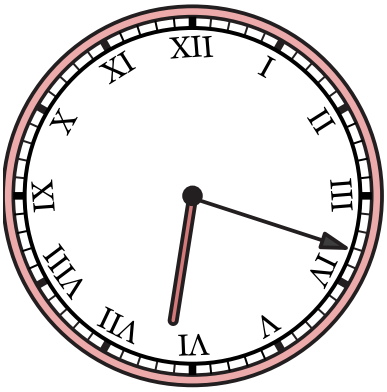

8) 1:10

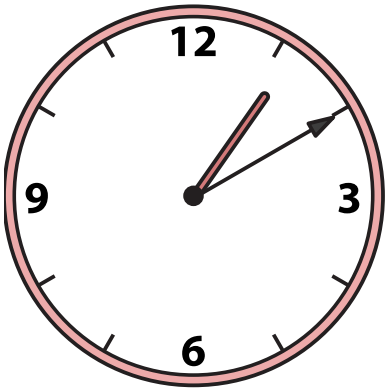

9)

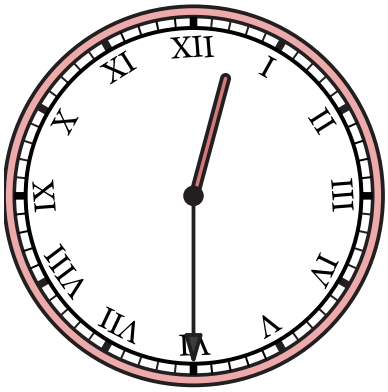

12:30