Creating Clocks Name:

**Draw the hour and minute hand on the clock so it represents the time shown.**

**1)**

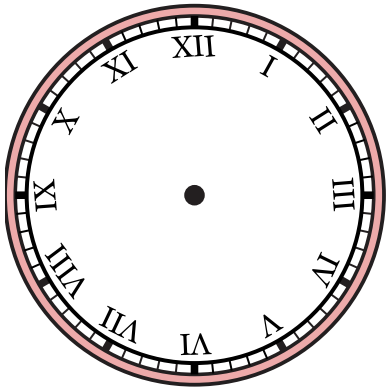

10:21

**2)** 1:48

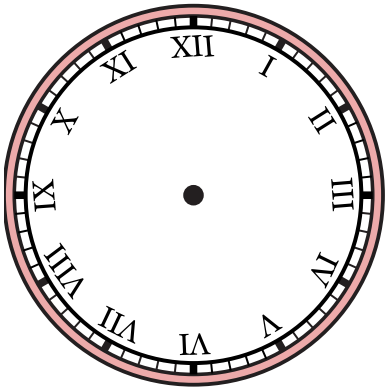


**3)** 6:36

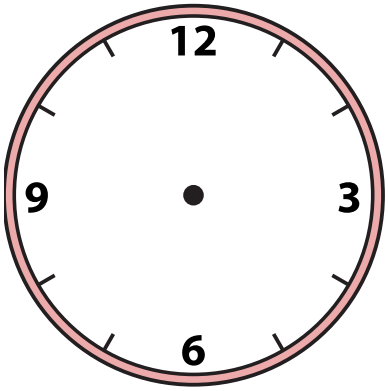


**4)** 5:25

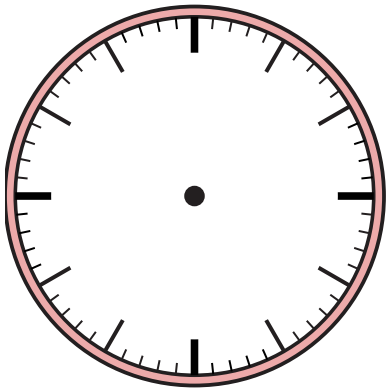

**5)** 7:48

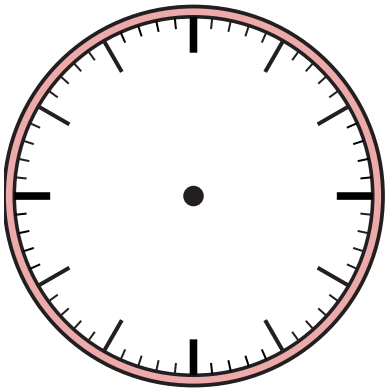

**6)**

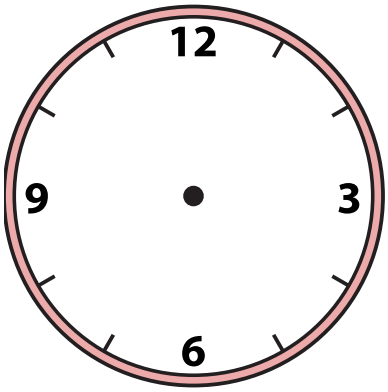

10:14

**7)**

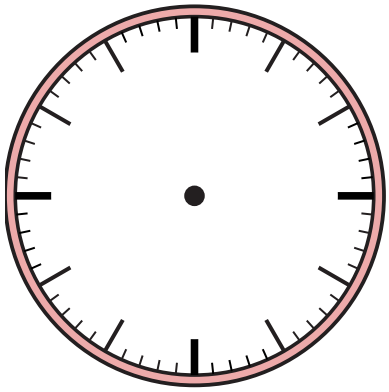

10:27

**8)**

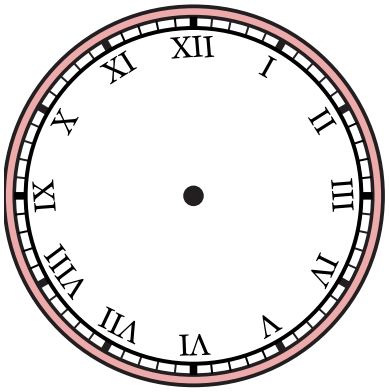

12:51

**9)** 9:10

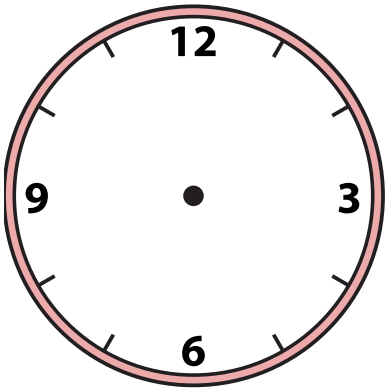




| 1-9 | 89 | 78 | 67 | 56 | 44 | 33 | 22 | 11 | 0 |
|---|---|---|---|---|---|---|---|---|---|

**Draw the hour and minute hand on the clock so it represents the time shown.**

**1)**

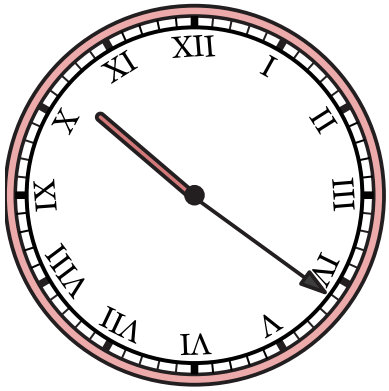

10:21

**2)** 1:48

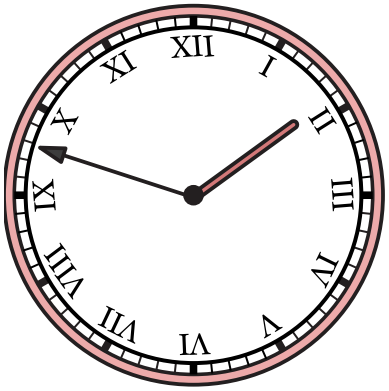


**3)** 6:36

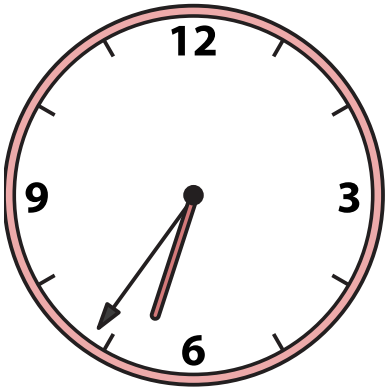


**4)** 5:25

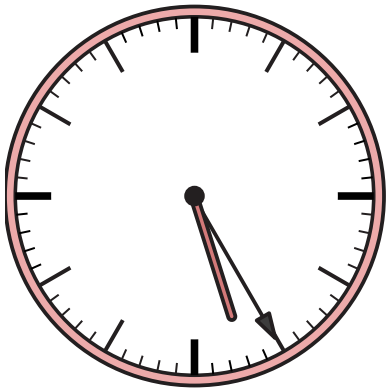

**5)** 7:48

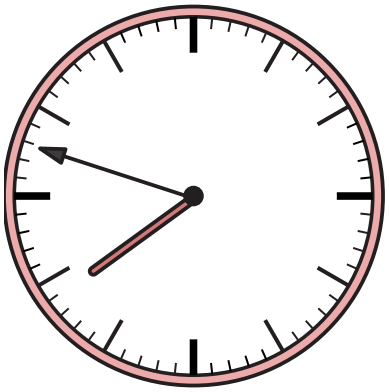

**6)**

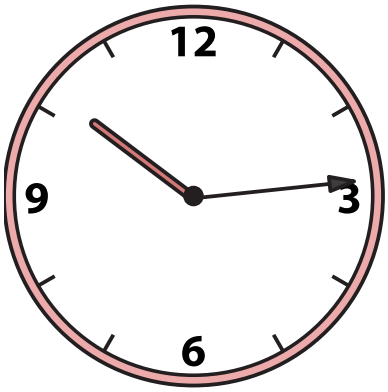

10:14

**7)**

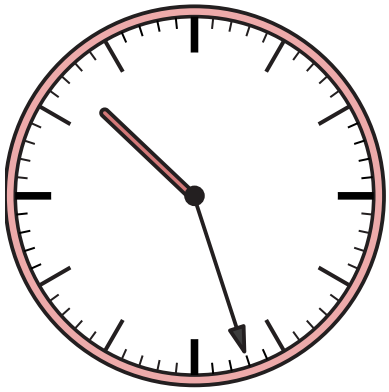

10:27

**8)**

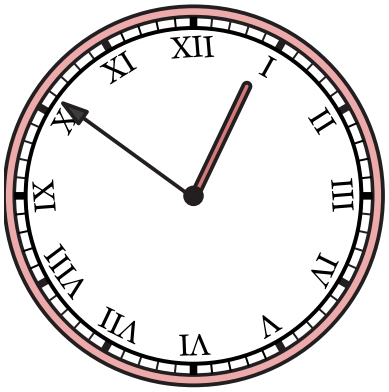

12:51

**9)** 9:10

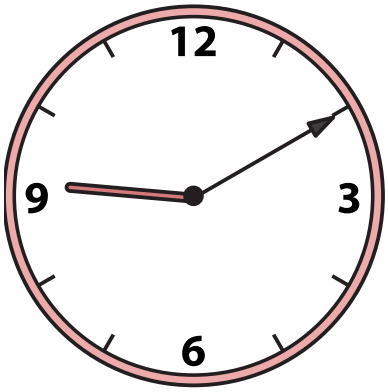




| 1-9 | 89 | 78 | 67 | 56 | 44 | 33 | 22 | 11 | 0 |
|---|---|---|---|---|---|---|---|---|---|