Creating Clocks Name:

Draw the hour and minute hand on the clock so it represents the time shown.

1) 3:30

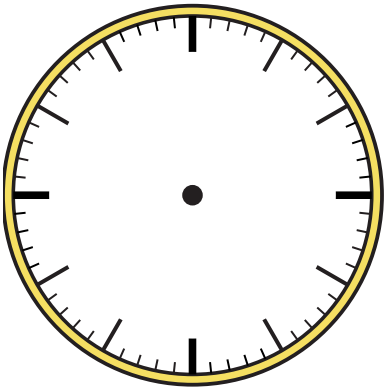

2)

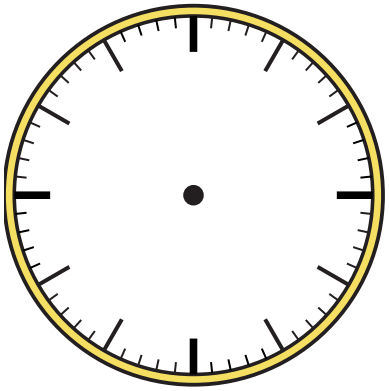

12:45

3)

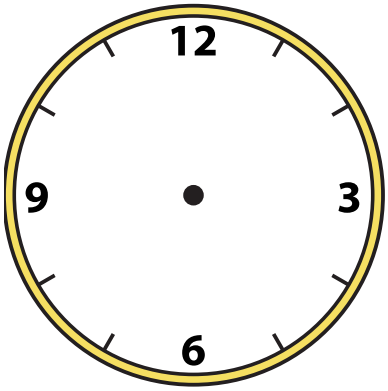

12:00

4)

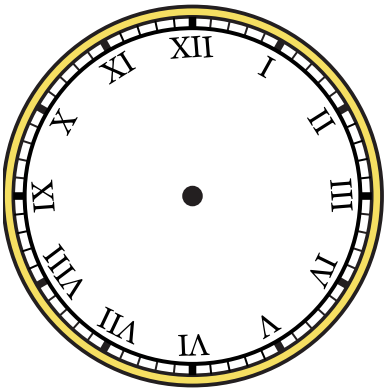

11:15

5)

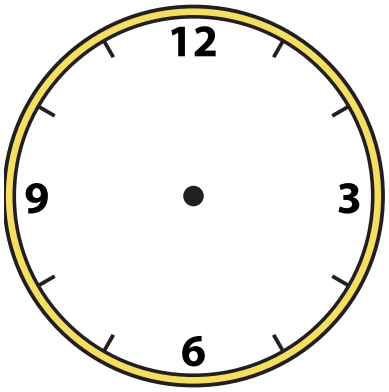

10:45

6) 2:30

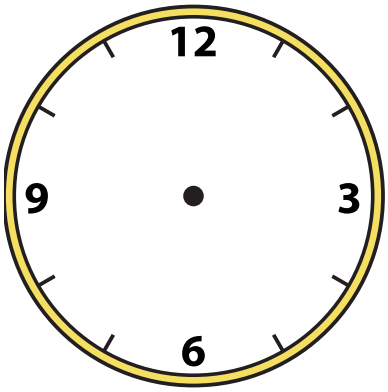

7) 7:30

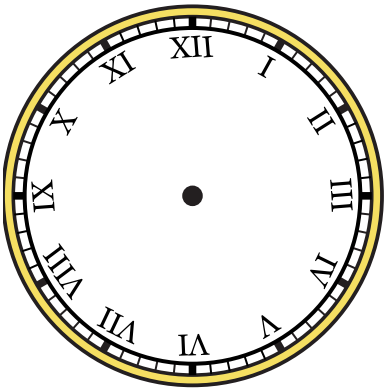

8)

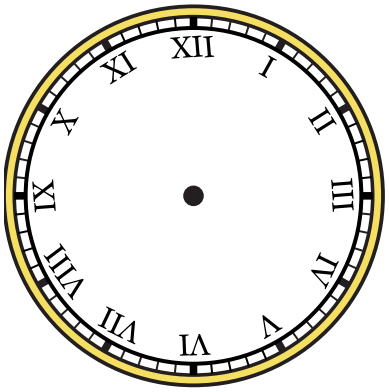

12:00

9) 6:15

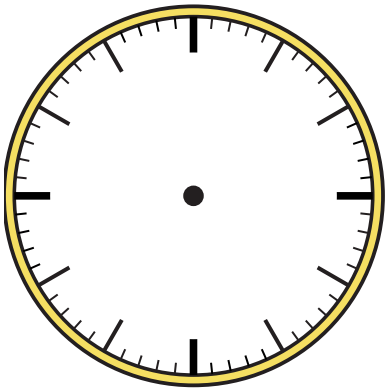

Creating Clocks

Name: **Answer Key**

Draw the hour and minute hand on the clock so it represents the time shown.

1) 3:30

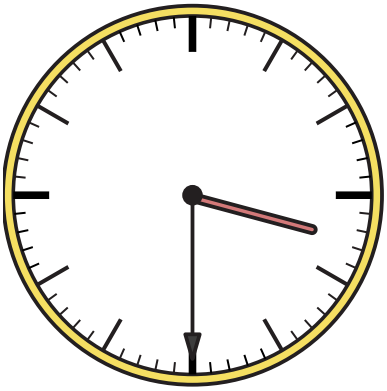

2)

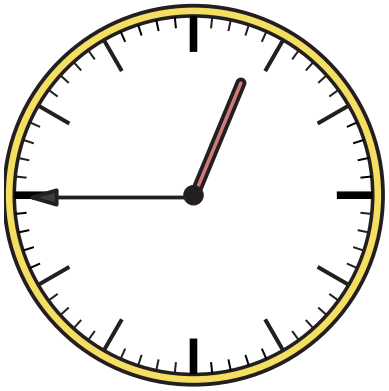

12:45

3)

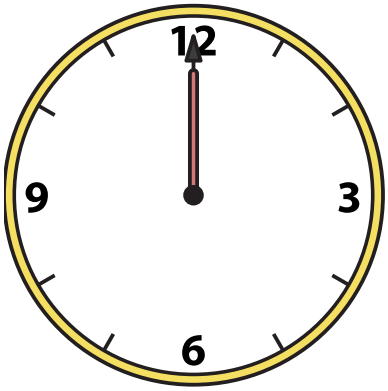

12:00

4)

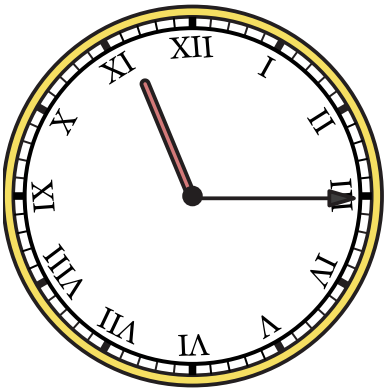

11:15

5)

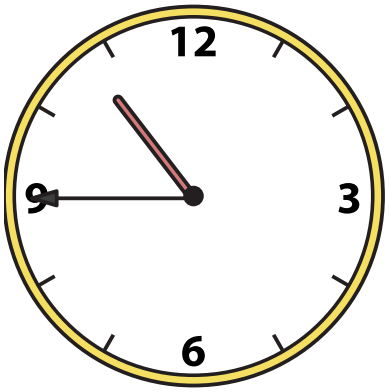

10:45

6) 2:30

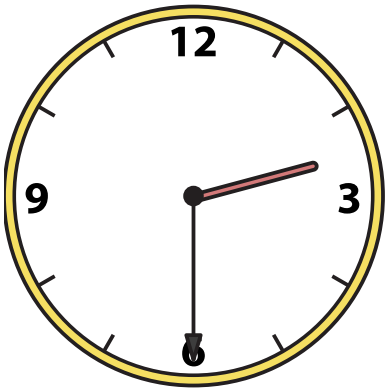

7) 7:30

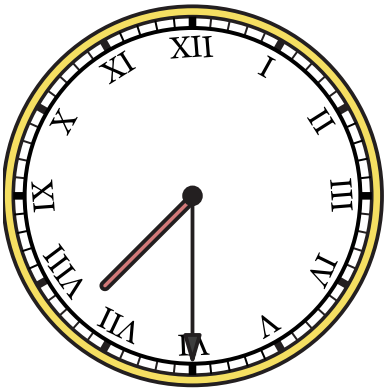

8)

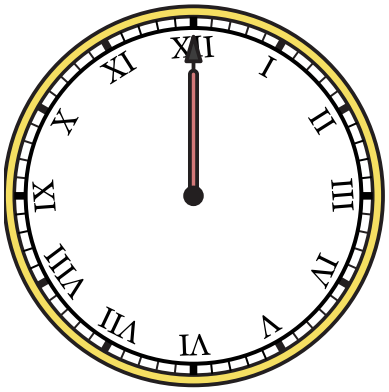

12:00

9) 6:15

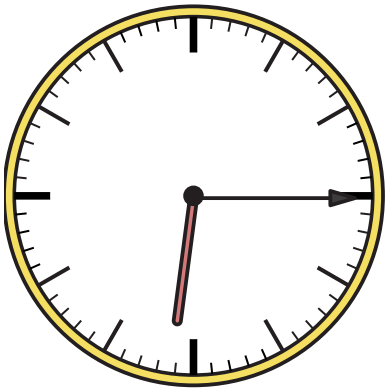