Creating Clocks Name:

Draw the hour and minute hand on the clock so it represents the time shown.

1) 3:00

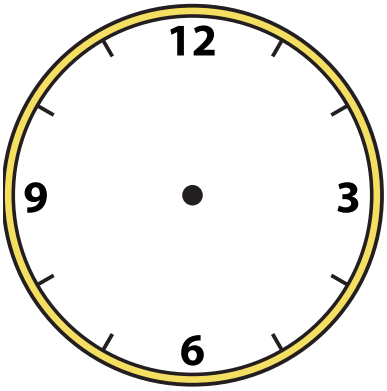

2)

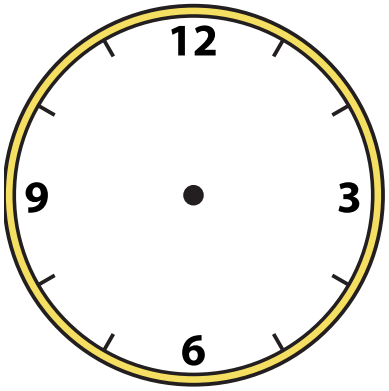

10:00

3) 5:30

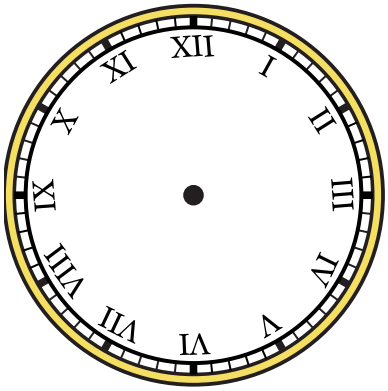

4) 7:00

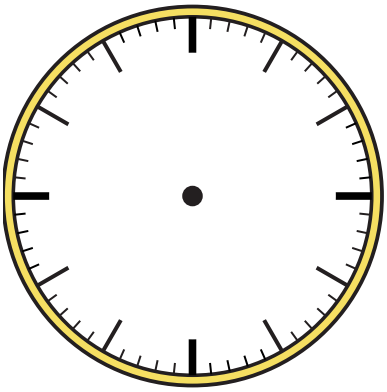

5)

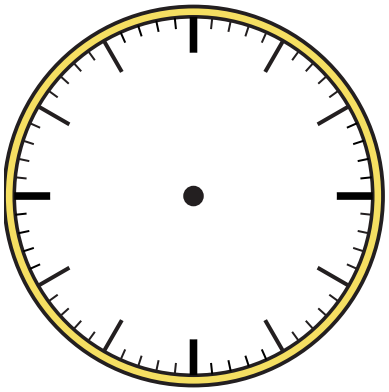

10:30

6) 2:15

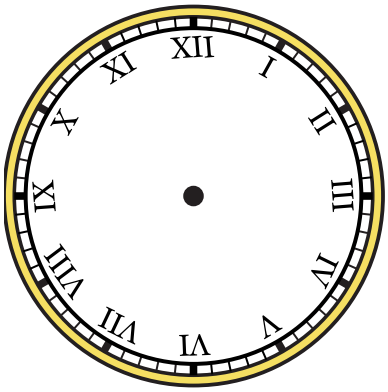

7) 7:45

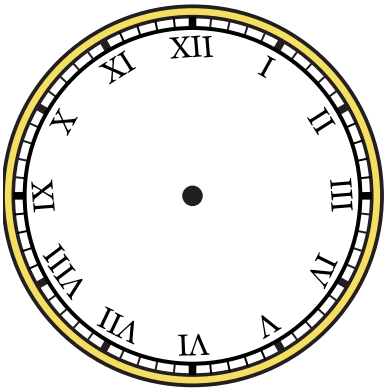

8) 9:30

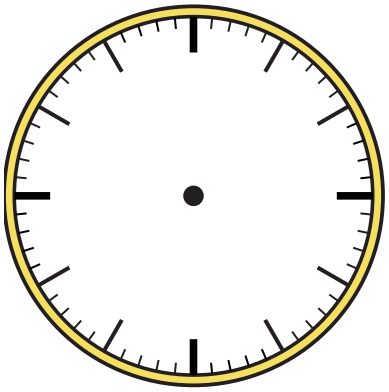

9) 1:15

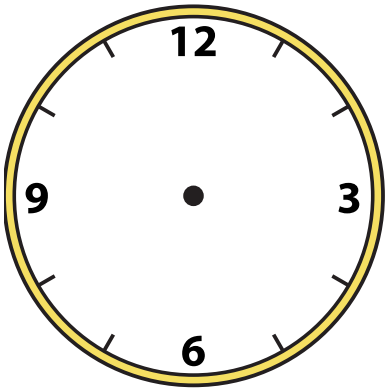

Creating Clocks Name: **Answer Key**

Draw the hour and minute hand on the clock so it represents the time shown.

1) 3:00

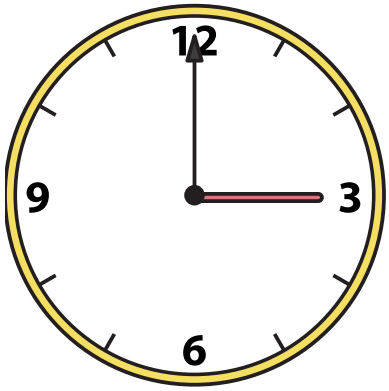

2)

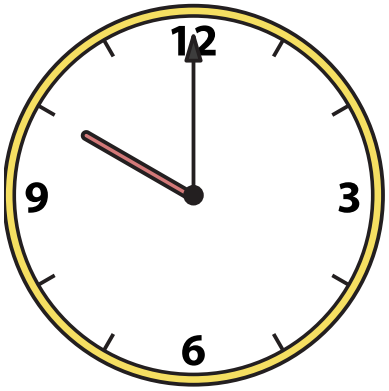

10:00

3) 5:30

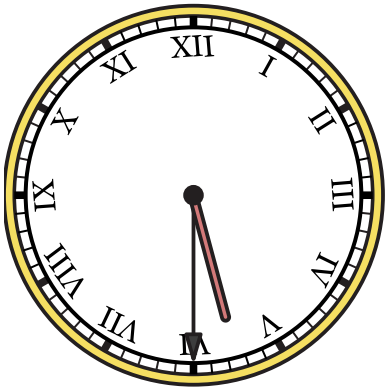

4) 7:00

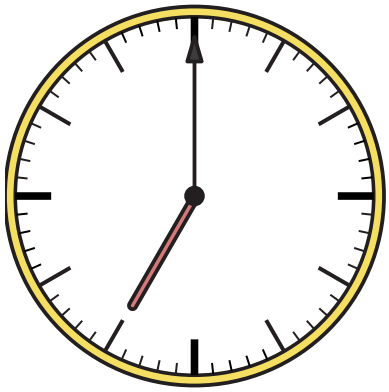

5)

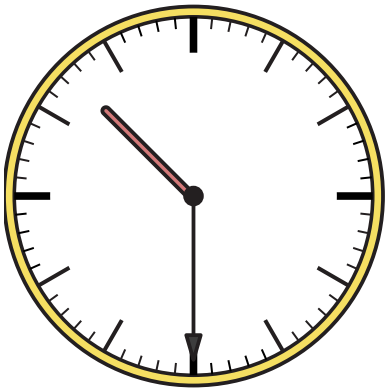

10:30

6) 2:15

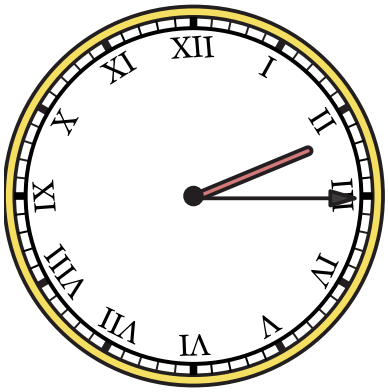

7) 7:45

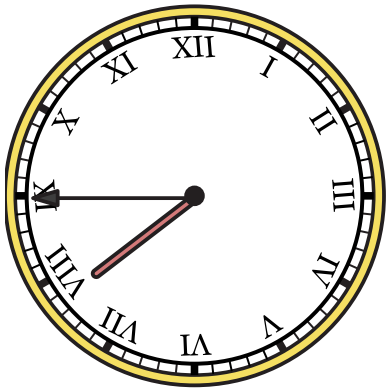

8) 9:30

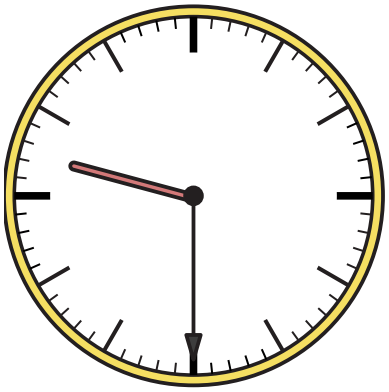

9) 1:15

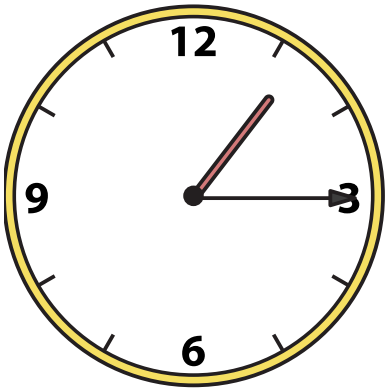