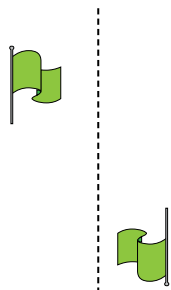




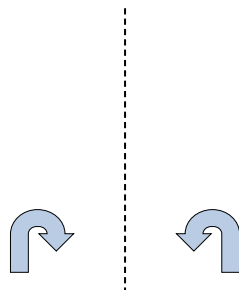
Determine if the shape is translating (slide), rotating (turn) or reflecting (flip).

Answers

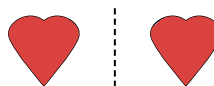
1)




2)




3)



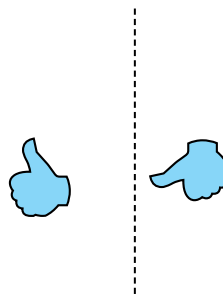
4)



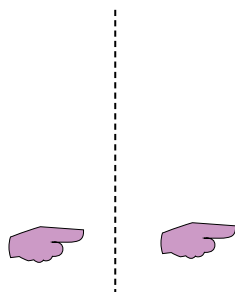
5)



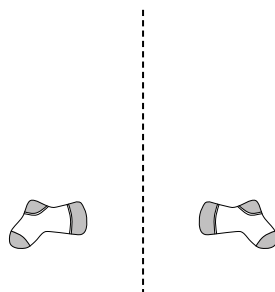
6)



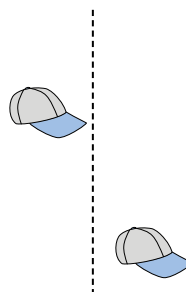
7)



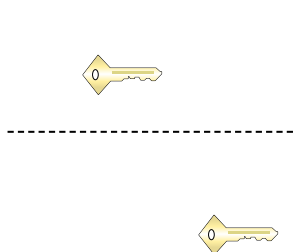
8)



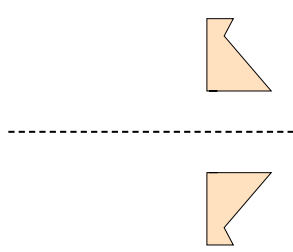
9)




10)



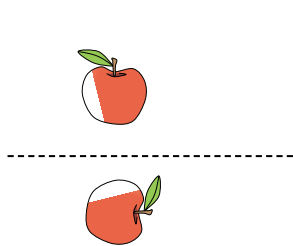
11)



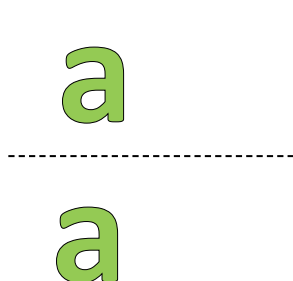
12)



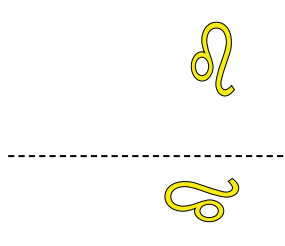
13)



14)



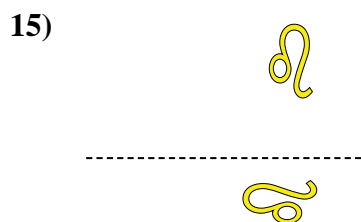


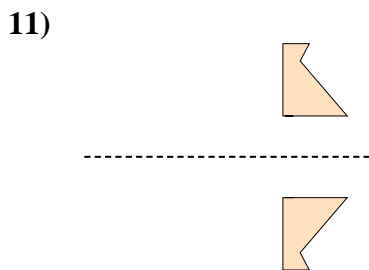
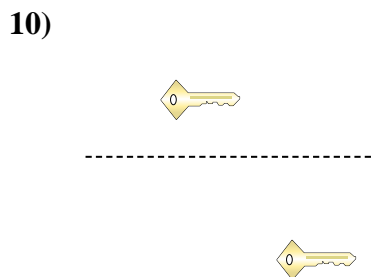
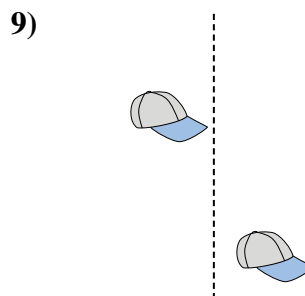
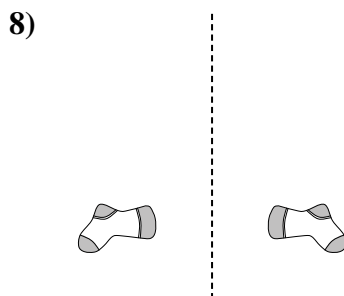
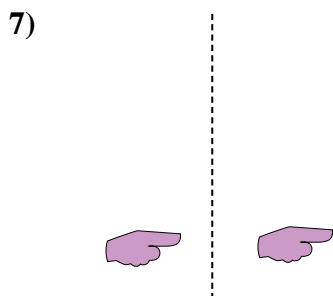


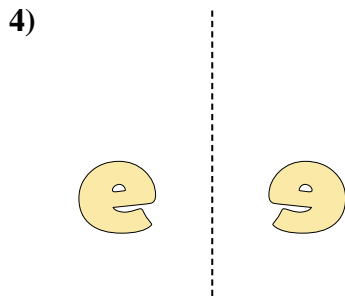
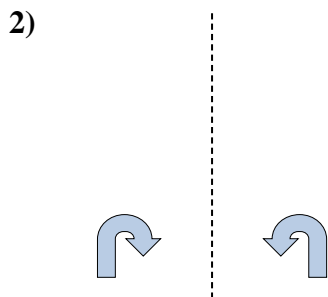

15)



1. _____
2. _____
3. _____
4. _____
5. _____
6. _____
7. _____
8. _____
9. _____
10. _____
11. _____
12. _____
13. _____
14. _____
15. _____



Determine if the shape is translating (slide), rotating (turn) or reflecting (flip).



Answers

1. rotating

2. reflecting

3. reflecting

4. reflecting

5. translating

6. rotating

7. translating

8. reflecting

9. translating

10. translating

11. reflecting

12. rotating

13. rotating

14. translating

15. rotating