Identifying Regular & Irregular Shapes

Name:

Determine if the shape shown is a regular shape or an irregular shape.

1)

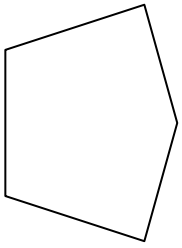

2)

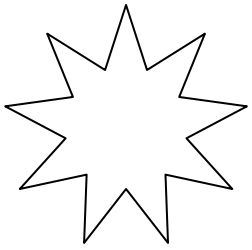

3)

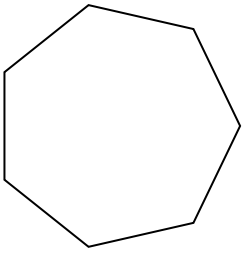

4)

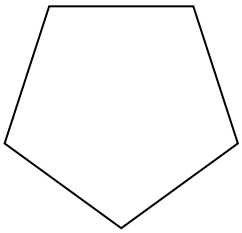

5)

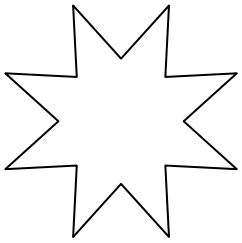

6)

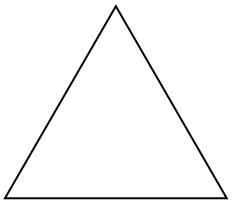

7)

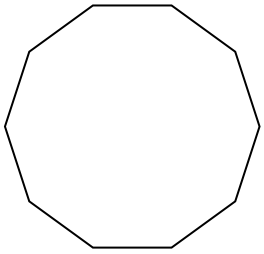

8)

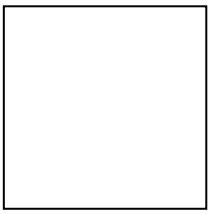

9)

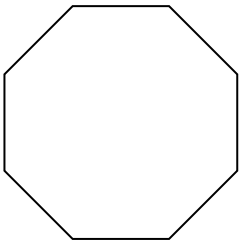

10)

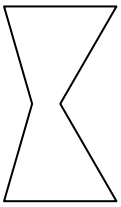

11)

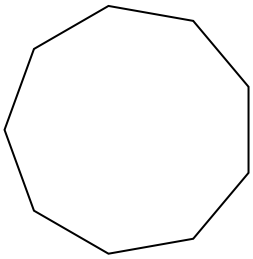

12)

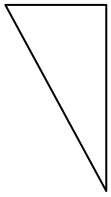

13)

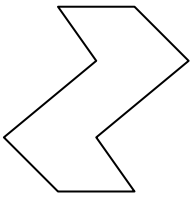

14)

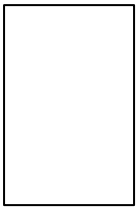

15)

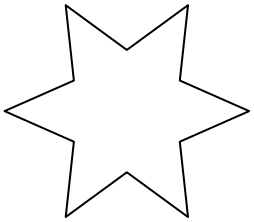

Answers

1. _____
2. _____
3. _____
4. _____
5. _____
6. _____
7. _____
8. _____
9. _____
10. _____
11. _____
12. _____
13. _____
14. _____
15. _____

1-10	93	87	80	73	67	60	53	47	40	33
11-15	27	20	13	7	0					

Identifying Regular & Irregular Shapes

Name: **Answer Key**

Determine if the shape shown is a regular shape or an irregular shape.

1)

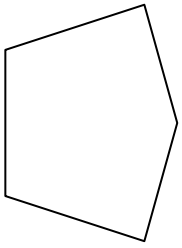

2)

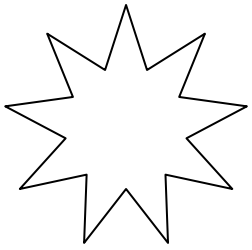

3)

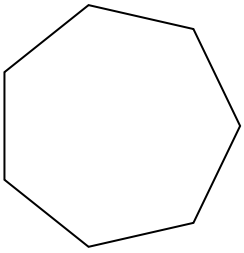

4)

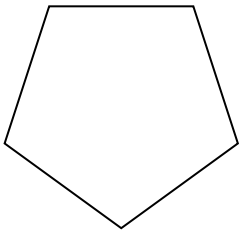

5)

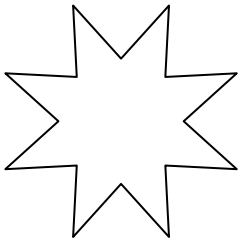

6)

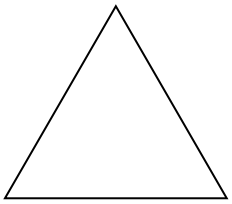

7)

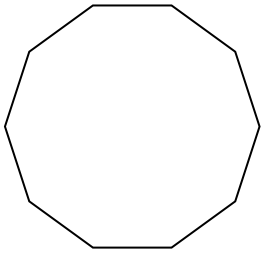

8)

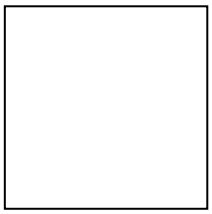

9)

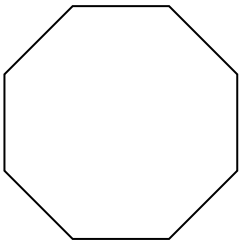

10)

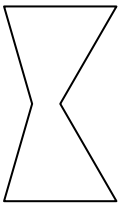

11)

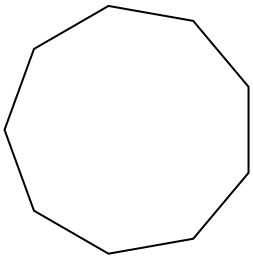

12)

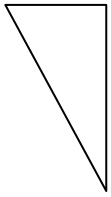

13)

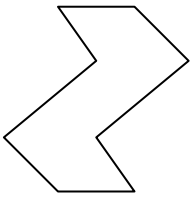

14)

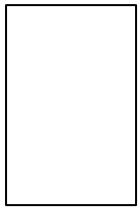

15)

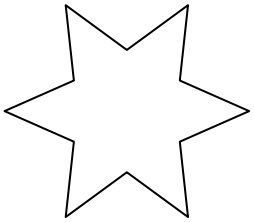

Answers

1. Irregular
2. Irregular
3. Regular
4. Regular
5. Irregular
6. Regular
7. Regular
8. Regular
9. Regular
10. Irregular
11. Regular
12. Irregular
13. Irregular
14. Irregular
15. Irregular

1-10	93	87	80	73	67	60	53	47	40	33
11-15	27	20	13	7	0					