Reading a Pie Graph

Name:

Use the graph to solve.

Favorite Superhero

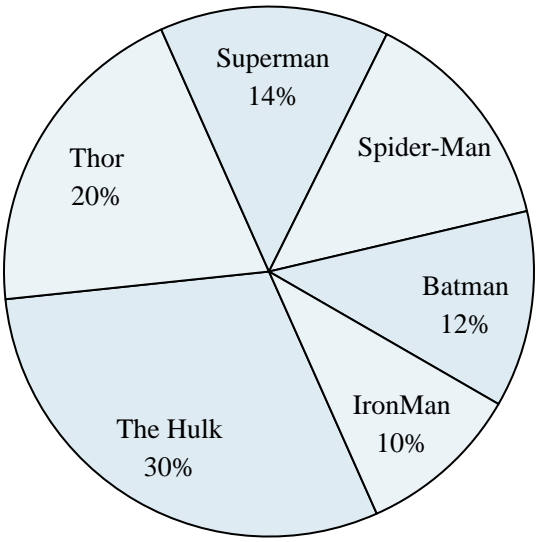

1) What percent of people said IronMan was their favorite?

2) What percent of people said either Thor or The Hulk was their favorite?

3) Which hero was the least popular?

4) Which hero was the most popular?

5) Which two heroes did about half the people say was their favorite?

Time Spent on Homework

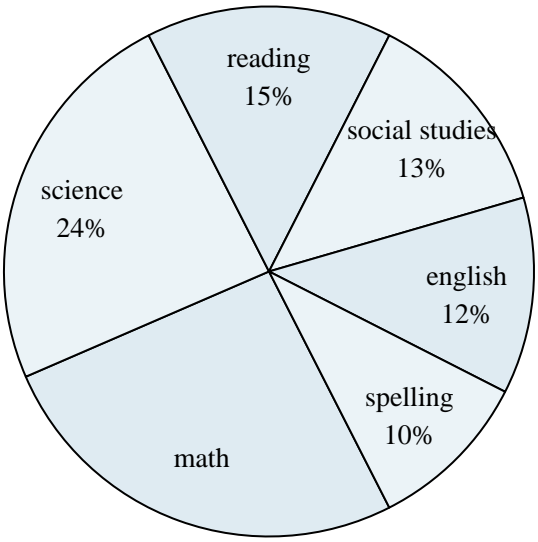

6) The least time was spent on which subject?

7) Which two subjects accounted for about half the time spent?

8) What percent of the time was spent working on social studies?

9) The most time was spent on which subject?

10) What is the combined amount of time spent on science and reading?

Answers

1. _____
2. _____
3. _____
4. _____
5. _____
6. _____
7. _____
8. _____
9. _____
10. _____

1-10	90	80	70	60	50	40	30	20	10	0

Reading a Pie Graph

Name: **Answer Key**

Use the graph to solve.

Favorite Superhero

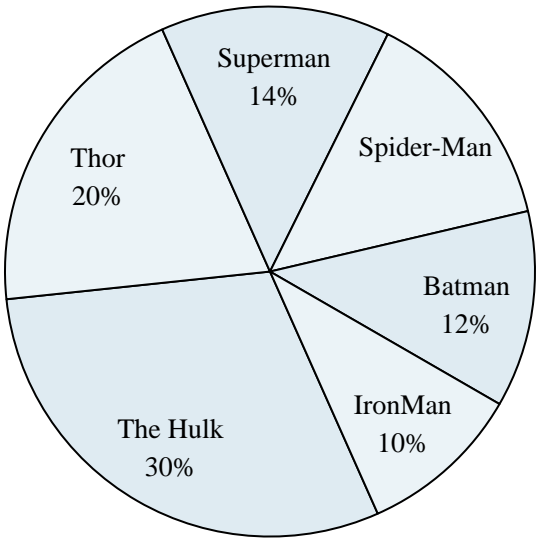

1) What percent of people said IronMan was their favorite?

2) What percent of people said either Thor or The Hulk was their favorite?

3) Which hero was the least popular?

4) Which hero was the most popular?

5) Which two heroes did about half the people say was their favorite?

Time Spent on Homework

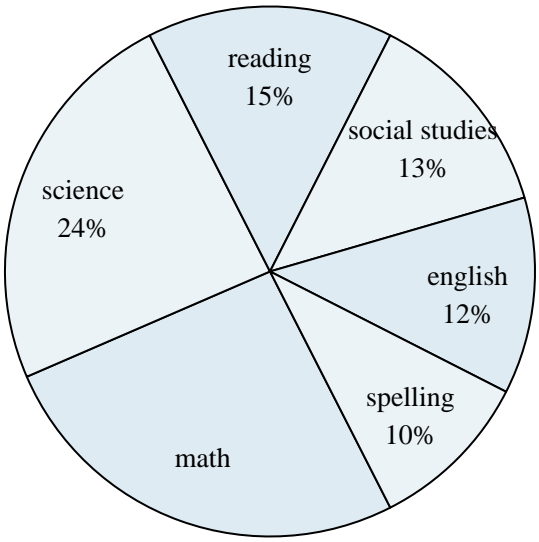

6) The least time was spent on which subject?

7) Which two subjects accounted for about half the time spent?

8) What percent of the time was spent working on social studies?

9) The most time was spent on which subject?

10) What is the combined amount of time spent on science and reading?

Answers

1. **10%**
2. **50%**
3. **IronMan**
4. **The Hulk**
5. **The Hulk & Thor**
6. **spelling**
7. **math & science**
8. **13%**
9. **math**
10. **39%**

1-10	90	80	70	60	50	40	30	20	10	0