Reflecting on a Coordinate Plane

Name:

Reflect each shape as described.

1)

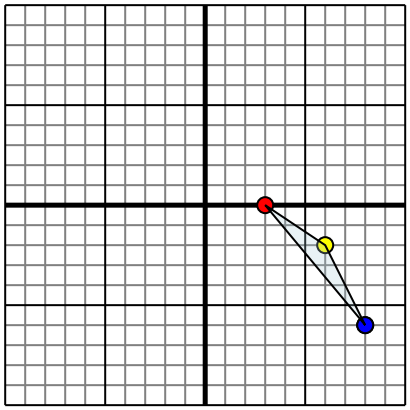

The shape above has the following coordinates:

A. (3,0)

B. (6,-2)

C. (8,-6)

Reflect the shape over the X axis.

2)

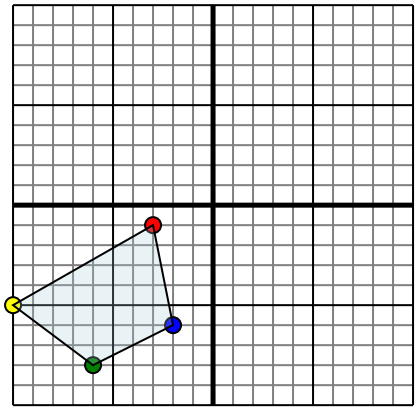

The shape above has the following coordinates:

A. (-3,-1)

B. (-10,-5)

C. (-6,-8)

D. (-2,-6)

Reflect the shape over the X axis.

3)

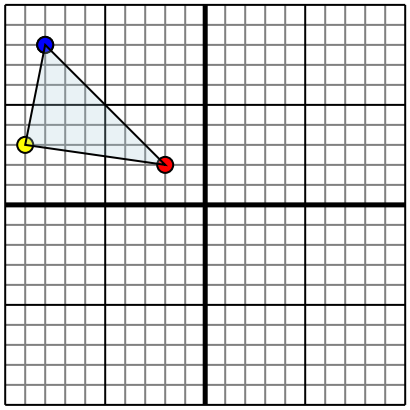

The shape above has the following coordinates:

A. (-2,2)

B. (-9,3)

C. (-8,8)

Reflect the shape over the X axis.

4)

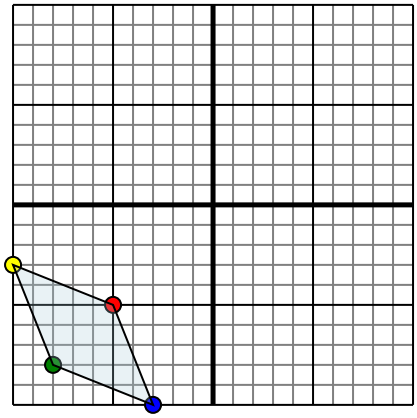

The shape above has the following coordinates:

A. (-5,-5)

B. (-10,-3)

C. (-8,-8)

D. (-3,-10)

Reflect the shape over the Y axis.

Answers

1. ___ ___ ___ ___

2. ___ ___ ___ ___ ___

3. ___ ___ ___ ___

4. ___ ___ ___ ___ ___

Reflecting on a Coordinate Plane

Name: **Answer Key**

Reflect each shape as described.

1)

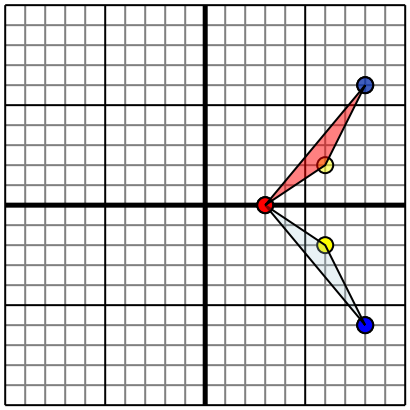

The shape above has the following coordinates:

A. (3,0)

B. (6,-2)

C. (8,-6)

Reflect the shape over the X axis.

2)

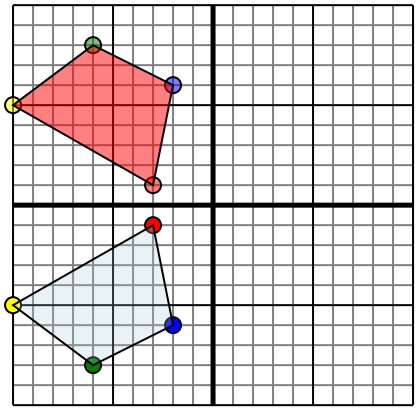

The shape above has the following coordinates:

A. (-3,-1)

B. (-10,-5)

C. (-6,-8)

D. (-2,-6)

Reflect the shape over the X axis.

3)

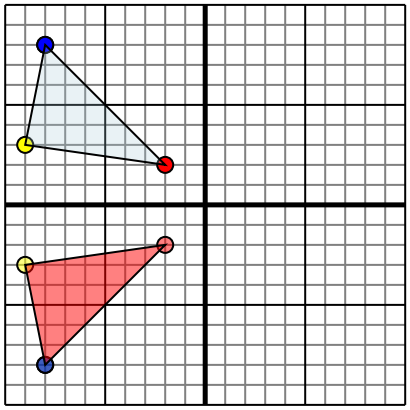

The shape above has the following coordinates:

A. (-2,2)

B. (-9,3)

C. (-8,8)

Reflect the shape over the X axis.

4)

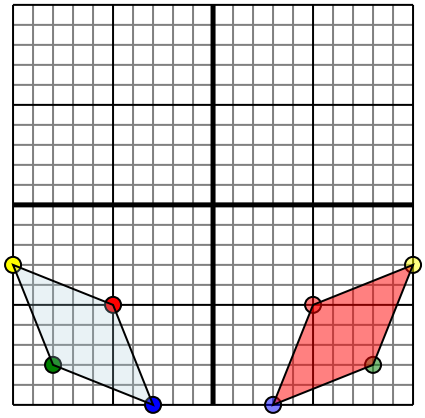

The shape above has the following coordinates:

A. (-5,-5)

B. (-10,-3)

C. (-8,-8)

D. (-3,-10)

Reflect the shape over the Y axis.

Answers

1. 3,0 6,2 8,6 Graph
2. -3,1 -10,5 -6,8 -2,6 Graph
3. -2,-2 -9,-3 -8,-8 Graph
4. 5,-5 10,-3 8,-8 3,-10 Graph