Determine which statements about the graph are true.

Answers

1. _____

2. _____

3. _____

1)

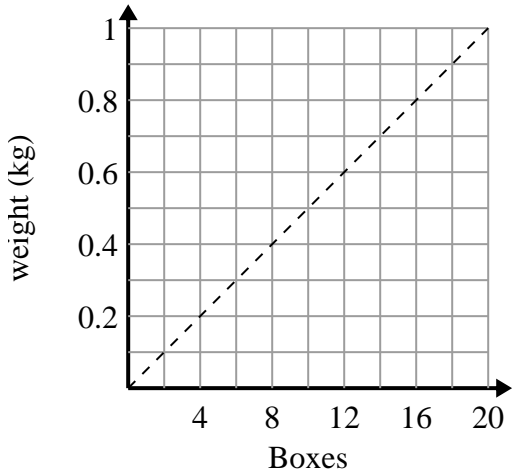

A. The point (18 , 0.9) shows that 18 boxes weigh 0.9 kilograms.

B. The point (0.8 , 16) shows that 16 boxes weigh 0.8 kilograms.

C. The point (0.7 , 14) shows that 14 boxes weigh 0.7 kilograms.

D. The point (0.5 , 10) shows that 0.5 kilograms is the weight of 10 boxes.

2)

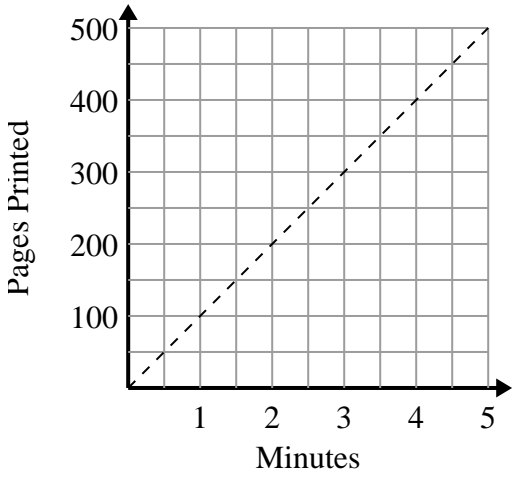

A. The point (200 , 2) shows that it takes 2 minutes to print 200 pages.

B. The point (3.5 , 350) shows that printing 350 pages will take 3.5 minutes.

C. The point (4 , 400) shows that printing 400 pages will take 4 minutes.

D. The point (250 , 2.5) shows that printing 250 pages will take 2.5 minutes.

3)

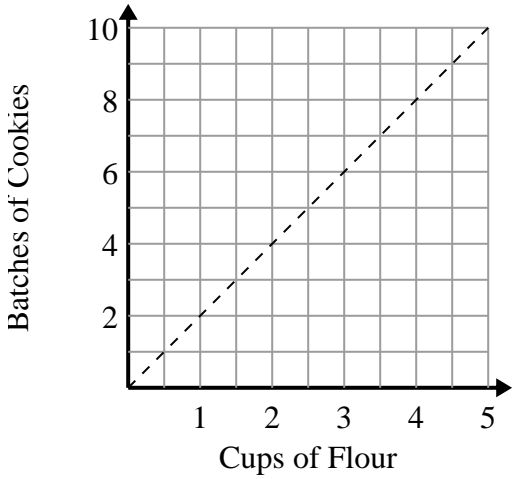

A. The point (6 , 3) shows that 6 batches of cookies require 3 cups of flour.

B. The point (4 , 2) shows that 4 batches of cookies require 2 cups of flour.

C. The point (2.5 , 5) shows that 5 batches of cookies require 2.5 cups of flour.

D. The point (3.5 , 7) shows that 7 batches of cookies require 3.5 cups of flour.

Determine which statements about the graph are true.

1)

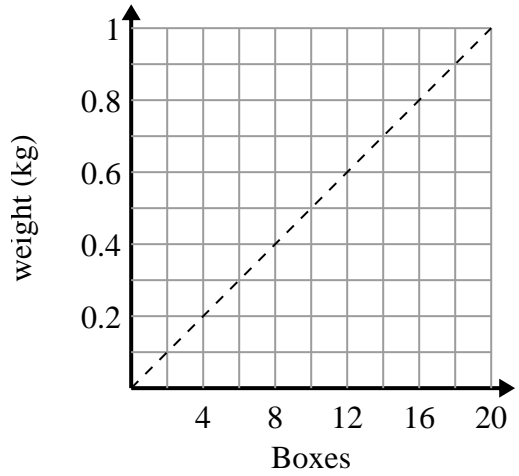

A. The point (18 , 0.9) shows that 18 boxes weigh 0.9 kilograms.

B. The point (0.8 , 16) shows that 16 boxes weigh 0.8 kilograms.

C. The point (0.7 , 14) shows that 14 boxes weigh 0.7 kilograms.

D. The point (0.5 , 10) shows that 0.5 kilograms is the weight of 10 boxes.

2)

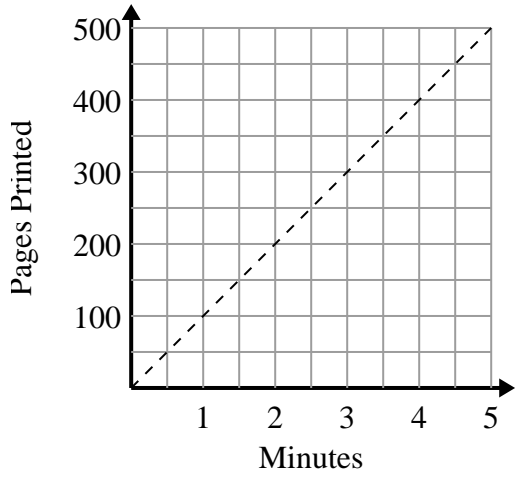

A. The point (200 , 2) shows that it takes 2 minutes to print 200 pages.

B. The point (3.5 , 350) shows that printing 350 pages will take 3.5 minutes.

C. The point (4 , 400) shows that printing 400 pages will take 4 minutes.

D. The point (250 , 2.5) shows that printing 250 pages will take 2.5 minutes.

3)

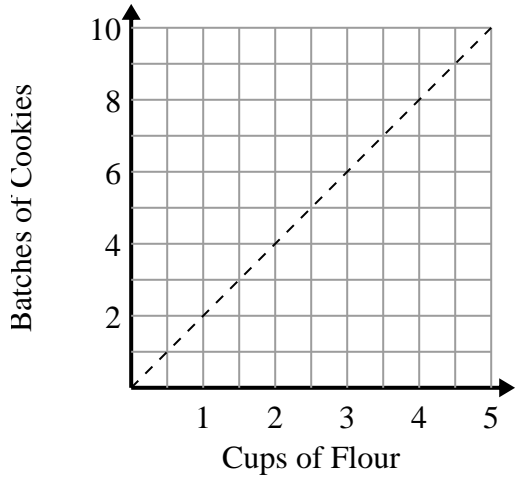

A. The point (6 , 3) shows that 6 batches of cookies require 3 cups of flour.

B. The point (4 , 2) shows that 4 batches of cookies require 2 cups of flour.

C. The point (2.5 , 5) shows that 5 batches of cookies require 2.5 cups of flour.

D. The point (3.5 , 7) shows that 7 batches of cookies require 3.5 cups of flour.

Answers

1. **A**
2. **B,C**
3. **C,D**