Naming Fractions

Name:

Determine which letter best describes the shaded portion.

1)

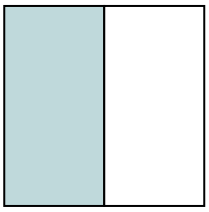

A. two-quarters
B. one-fourth
C. one-half

2)

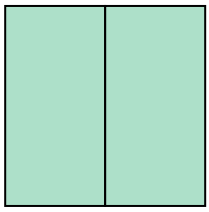

A. four-quarters
B. two-halves
C. one-quarter

3)

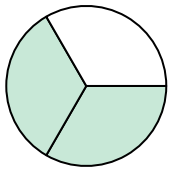

A. two-thirds
B. one-half
C. two-fourths

4)

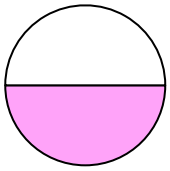

A. one-quarter
B. two-halves
C. one-half

5)

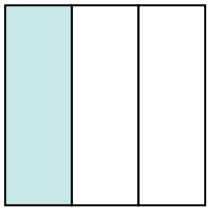

A. two-halves
B. one-half
C. one-third

6)

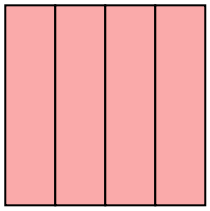

A. one-quarter
B. four-quarters
C. three-fourths

7)

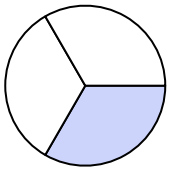

A. four-fourths
B. three-fourths
C. one-third

8)

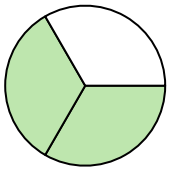

A. three-fourths
B. two-thirds
C. one-half

9)

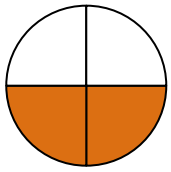

A. three-fourths
B. two-fourths
C. one-half

10)

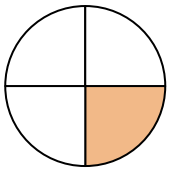

A. two-quarters
B. one-fourth
C. three-fourths

11)

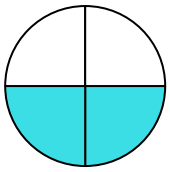

A. two-halves
B. four-fourths
C. two-quarters

12)

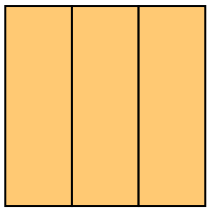

A. three-thirds
B. three-quarters
C. two-halves

Answers

1. _____
2. _____
3. _____
4. _____
5. _____
6. _____
7. _____
8. _____
9. _____
10. _____
11. _____
12. _____

1-10	92	83	75	67	58	50	42	33	25	17
11-12	8	0								

Naming Fractions

Name: **Answer Key**

Determine which letter best describes the shaded portion.

1)

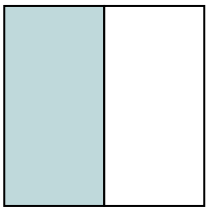

A. two-quarters
B. one-fourth
C. one-half

2)

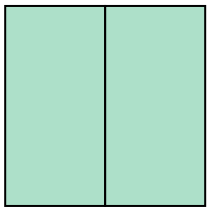

A. four-quarters
B. two-halves
C. one-quarter

3)

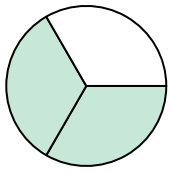

A. two-thirds
B. one-half
C. two-fourths

4)

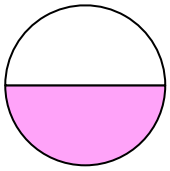

A. one-quarter
B. two-halves
C. one-half

5)

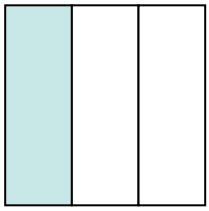

A. two-halves
B. one-half
C. one-third

6)

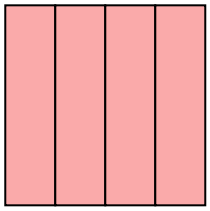

A. one-quarter
B. four-quarters
C. three-fourths

7)

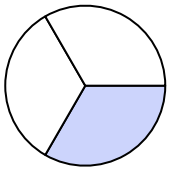

A. four-fourths
B. three-fourths
C. one-third

8)

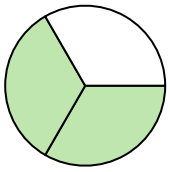

A. three-fourths
B. two-thirds
C. one-half

9)

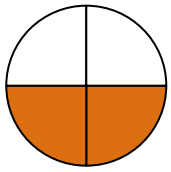

A. three-fourths
B. two-fourths
C. one-half

10)

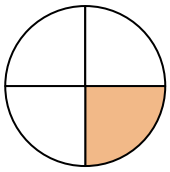

A. two-quarters
B. one-fourth
C. three-fourths

11)

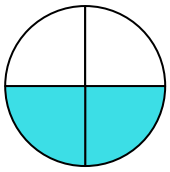

A. two-halves
B. four-fourths
C. two-quarters

12)

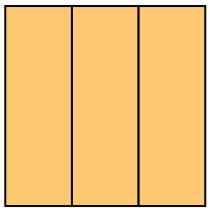

A. three-thirds
B. three-quarters
C. two-halves

Answers

1. C
2. B
3. A
4. C
5. C
6. B
7. C
8. B
9. B
10. B
11. C
12. A

1-10	92	83	75	67	58	50	42	33	25	17
11-12	8	0								