Multiplying Fractions by Whole Numbers (visual)

Name:

Use the visual model to solve each problem.

$^2/_4 \times 3 =$

To solve multiplication problems with fractions one strategy is to think of them as addition problems.
For example the problem above is the same as:
$^2/_4 + {}^2/_4 + {}^2/_4$

$^2/_4 \times 3 =$

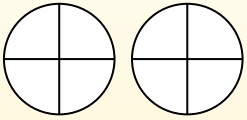

If we shade in 2/4 on the fractions below 3 times we can see a visual representation of the problem.

$^2/_4 \times 3 = 1\ ^2/_4$

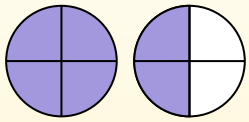

After shading it in we can see why 2/4 three times is equal to 1 whole and $^2/_4$.

1)

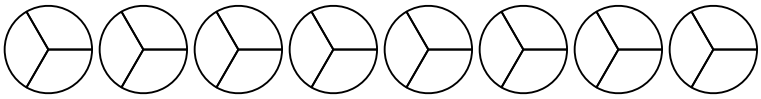

$\frac{2}{3} \times 6 =$

2)

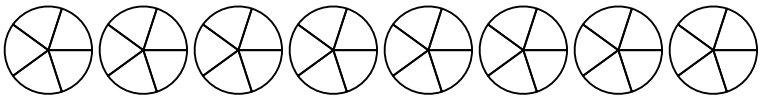

$\frac{1}{5} \times 2 =$

3)

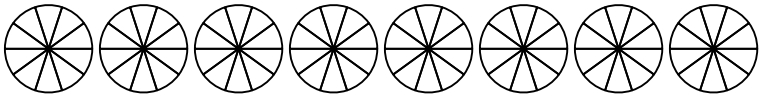

$\frac{6}{10} \times 4 =$

4)

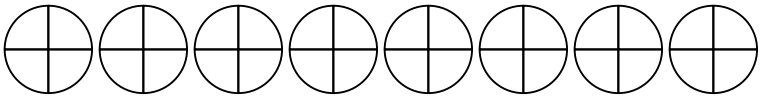

$\frac{3}{4} \times 6 =$

5)

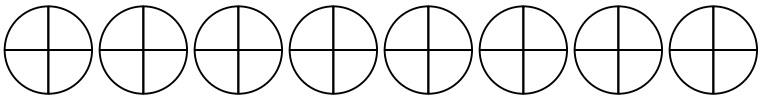

$\frac{3}{4} \times 3 =$

6)

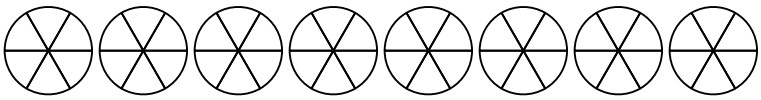

$\frac{4}{6} \times 7 =$

7)

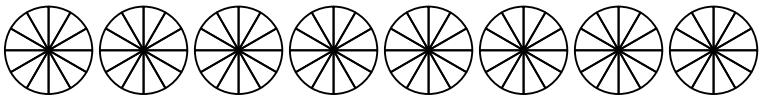

$\frac{10}{12} \times 7 =$

8)

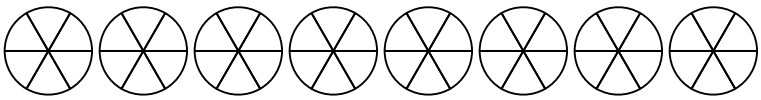

$\frac{2}{6} \times 7 =$

9)

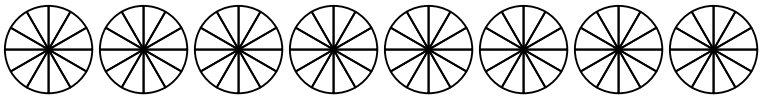

$\frac{2}{12} \times 2 =$

10)

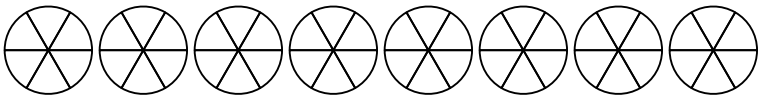

$\frac{1}{6} \times 4 =$

11)

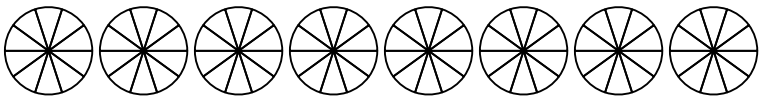

$\frac{5}{10} \times 5 =$

12)

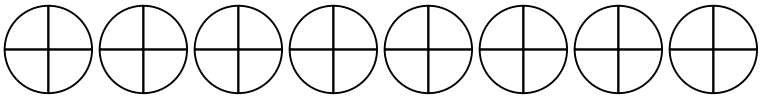

$\frac{1}{4} \times 4 =$

Answers

1. _____
2. _____
3. _____
4. _____
5. _____
6. _____
7. _____
8. _____
9. _____
10. _____
11. _____
12. _____

1-10	92	83	75	67	58	50	42	33	25	17
11-12	8	0								

Multiplying Fractions by Whole Numbers (visual) Name: **Answer Key**

Use the visual model to solve each problem.

$^2/_4 \times 3 =$

To solve multiplication problems with fractions one strategy is to think of them as addition problems.
For example the problem above is the same as:
$^2/_4 + {}^2/_4 + {}^2/_4$

$^2/_4 \times 3 =$

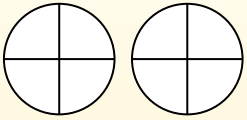

If we shade in 2/4 on the fractions below 3 times we can see a visual representation of the problem.

$^2/_4 \times 3 = 1\ ^2/_4$

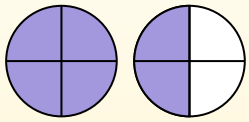

After shading it in we can see why 2/4 three times is equal to 1 whole and $^2/_4$.

1)

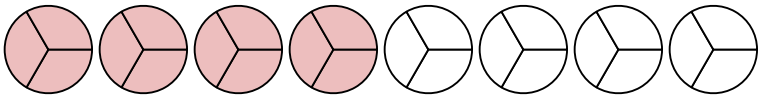

$\frac{2}{3} \times 6 =$

2)

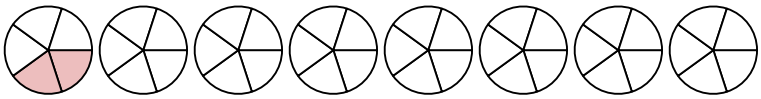

$\frac{1}{5} \times 2 =$

3)

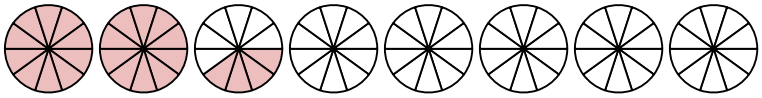

$\frac{6}{10} \times 4 =$

4)

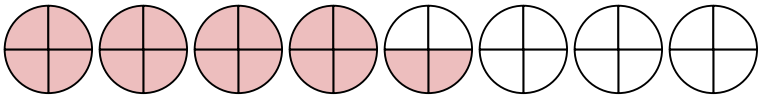

$\frac{3}{4} \times 6 =$

5)

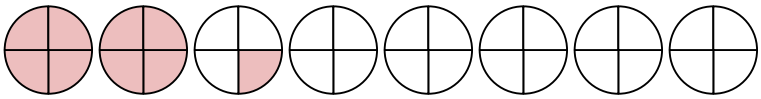

$\frac{3}{4} \times 3 =$

6)

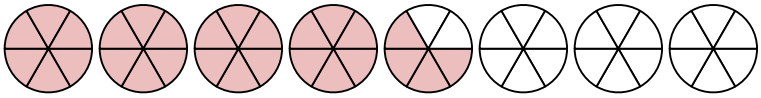

$\frac{4}{6} \times 7 =$

7)

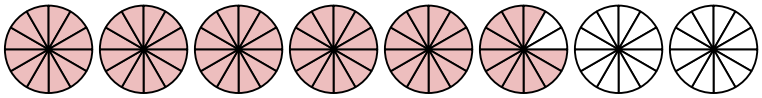

$\frac{10}{12} \times 7 =$

8)

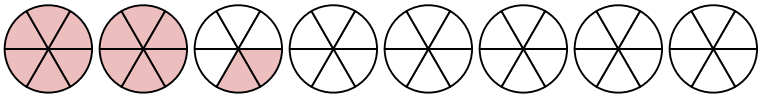

$\frac{2}{6} \times 7 =$

9)

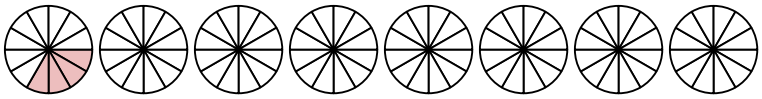

$\frac{2}{12} \times 2 =$

10)

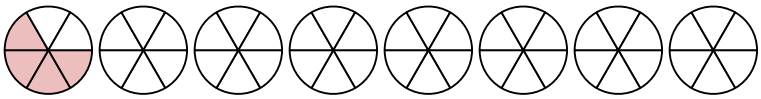

$\frac{1}{6} \times 4 =$

11)

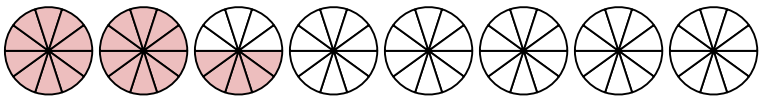

$\frac{5}{10} \times 5 =$

12)

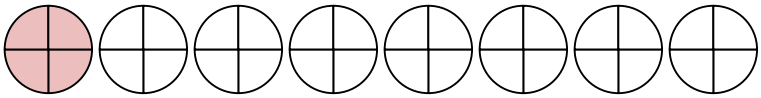

$\frac{1}{4} \times 4 =$

Answers

1. $4\ ^0/_3$
2. $^2/_5$
3. $2\ ^4/_{10}$
4. $4\ ^2/_4$
5. $2\ ^1/_4$
6. $4\ ^4/_6$
7. $5\ ^{10}/_{12}$
8. $2\ ^2/_6$
9. $^4/_{12}$
10. $^4/_6$
11. $2\ ^5/_{10}$
12. $1\ ^0/_4$