Counting Shapes

Name:

Count the number of shapes shown.

1) 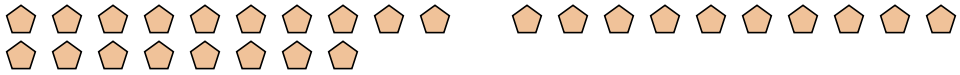

2) 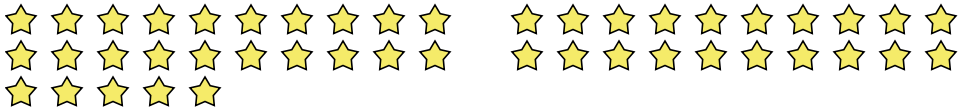

3) 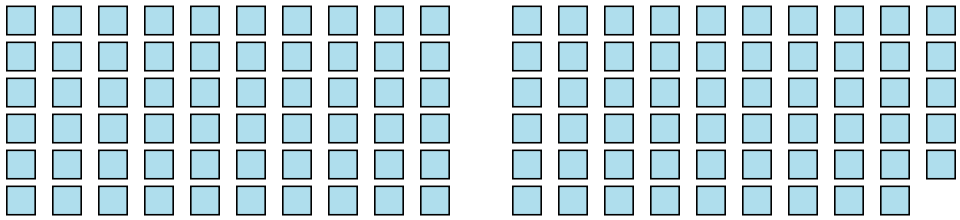

4) 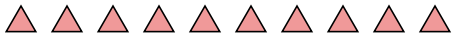

5) 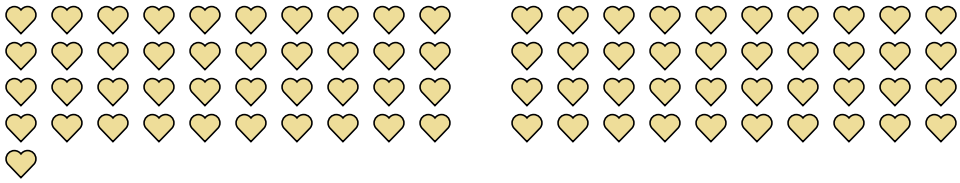

Answers

1. _____

2. _____

3. _____

4. _____

5. _____

1-5	80	60	40	20	0

Counting Shapes

Name: **Answer Key**

Count the number of shapes shown.

1) 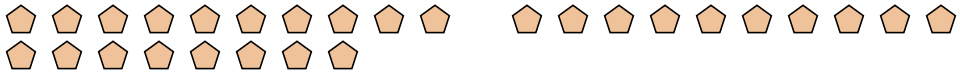

2) 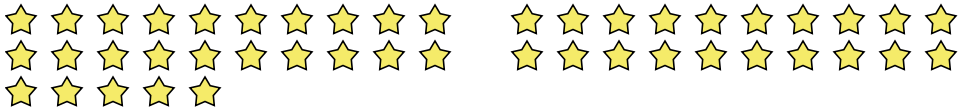

3) 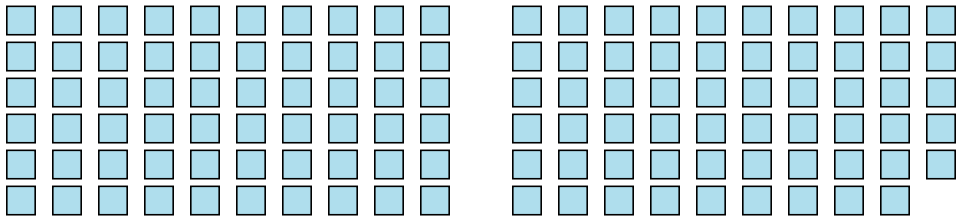

4) 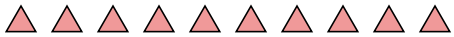

5) 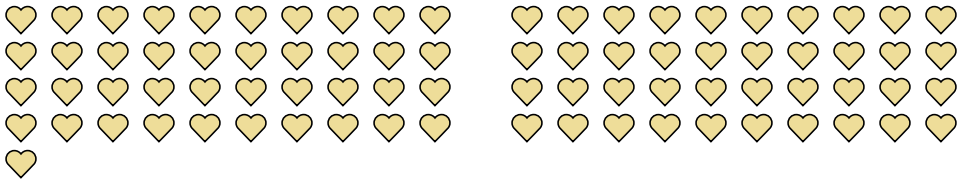

Answers

1. 28
2. 45
3. 119
4. 10
5. 81

1-5	80	60	40	20	0