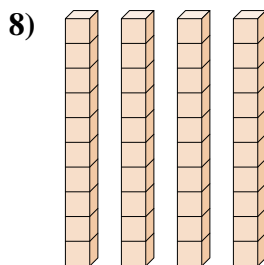
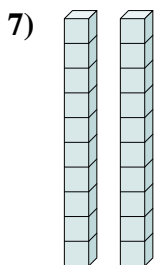
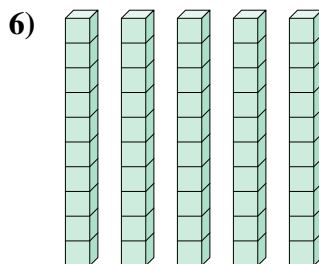
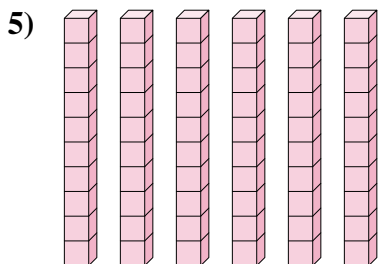

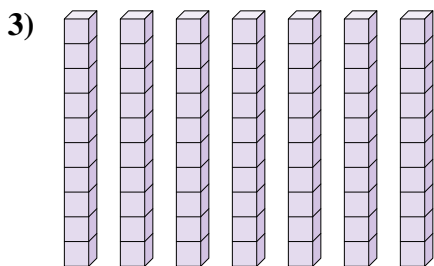






Determine the quantity of groups of ten. Then find the total number of smaller blocks.

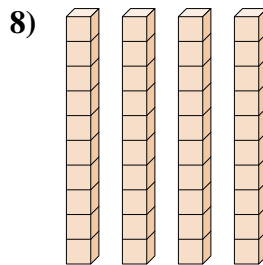
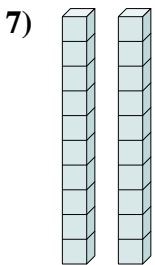
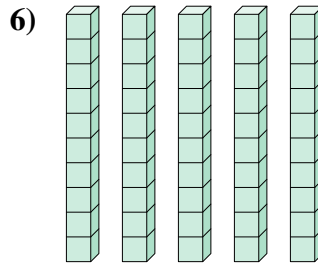
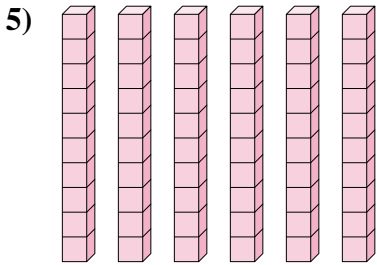
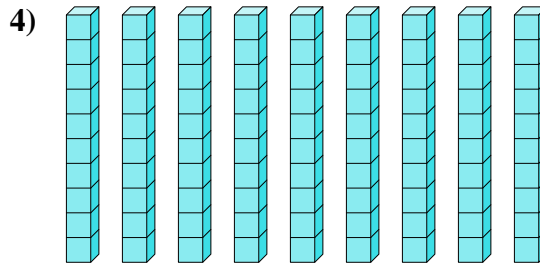
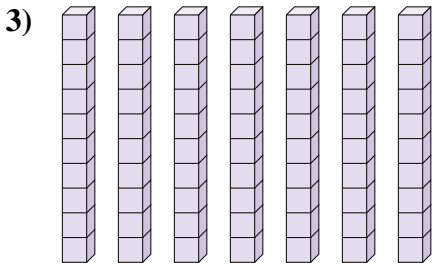

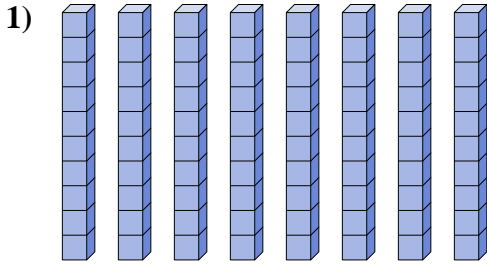
Answers



- 1. _____
- 2. _____
- 3. _____
- 4. _____
- 5. _____
- 6. _____
- 7. _____
- 8. _____



Determine the quantity of groups of ten. Then find the total number of smaller blocks.



Answers

1. 8 80

2. 3 30

3. 7 70

4. 9 90

5. 6 60

6. 5 50

7. 2 20

8. 4 40