Finding Area

Name:

Find the area (in cm) of the rectangle shown.

1)

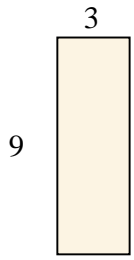

2)

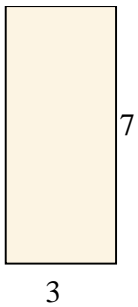

3)

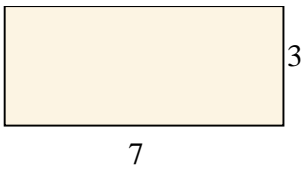

4)

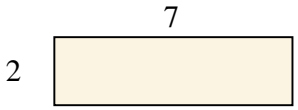

5)

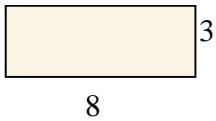

6)

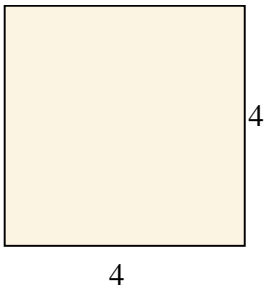

7)

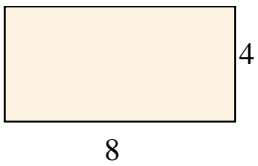

8)

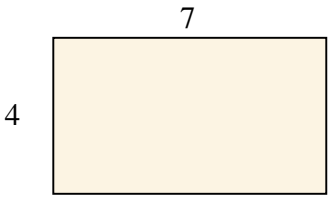

9)

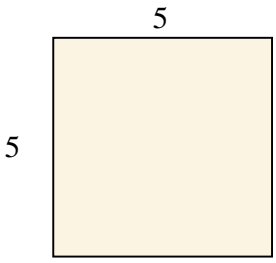

10)

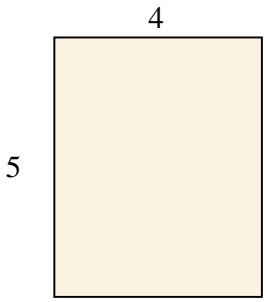

11)

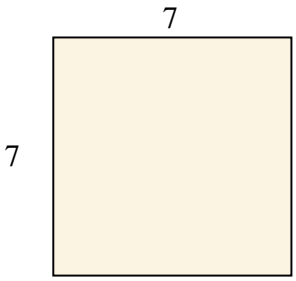

12)

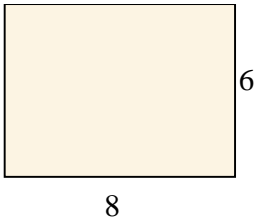

Answers

1. _____
2. _____
3. _____
4. _____
5. _____
6. _____
7. _____
8. _____
9. _____
10. _____
11. _____
12. _____

1-10	92	83	75	67	58	50	42	33	25	17
11-12	8	0								

Finding Area

Name: **Answer Key**

Find the area (in cm) of the rectangle shown.

1)

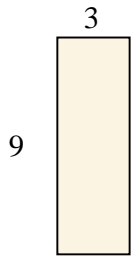

2)

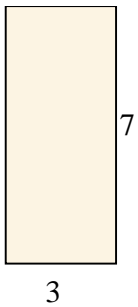

3)

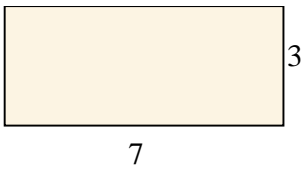

4)

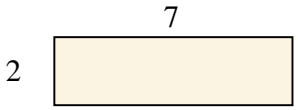

5)

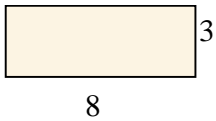

6)

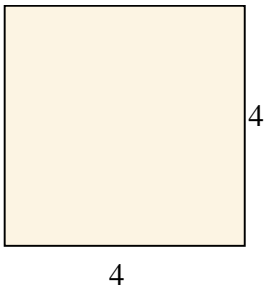

7)

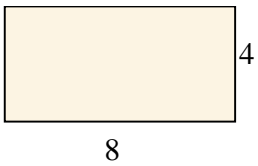

8)

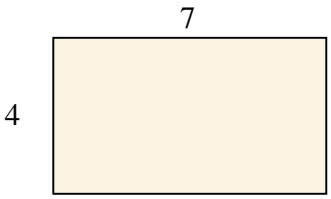

9)

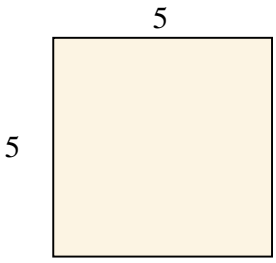

10)

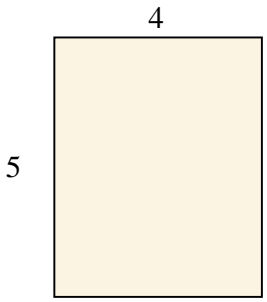

11)

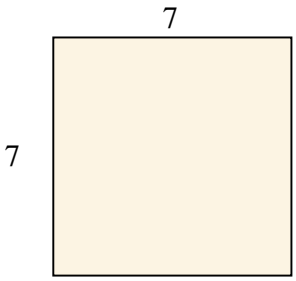

12)

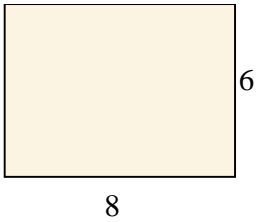

Answers

1. 27
2. 21
3. 21
4. 14
5. 24
6. 16
7. 32
8. 28
9. 25
10. 20
11. 49
12. 48

1-10	92	83	75	67	58	50	42	33	25	17
11-12	8	0								