Determining Area with Partial Blocks Name:

Find the area of each shaded section. Each block is 1 square unit (u^2).

1)

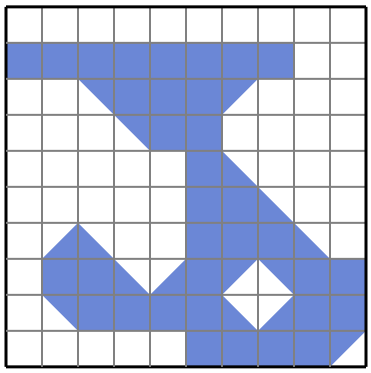

2)

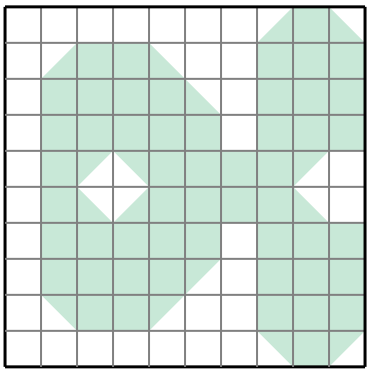

3)

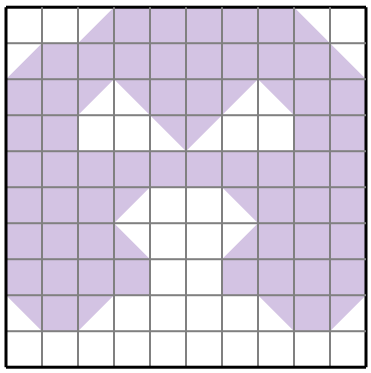

4)

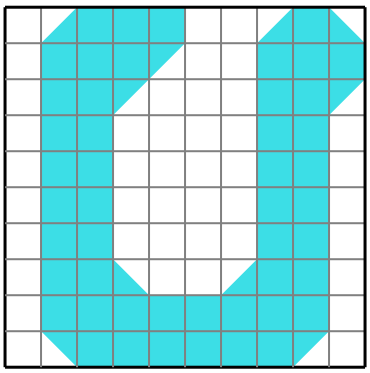

5)

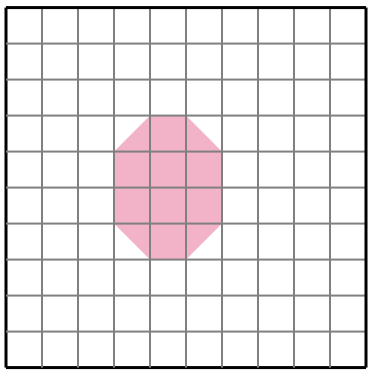

6)

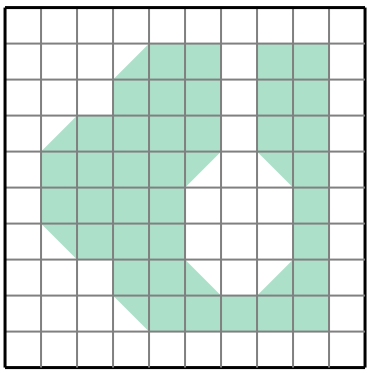

7)

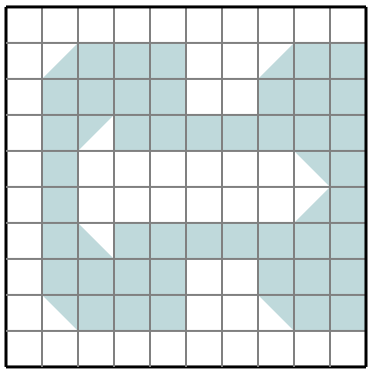

8)

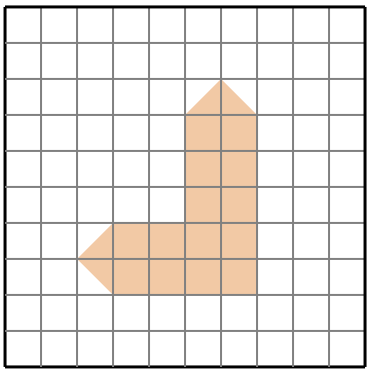

Answers

1. _____
2. _____
3. _____
4. _____
5. _____
6. _____
7. _____
8. _____

1-8	88	75	63	50	38	25	13	0

Determining Area with Partial Blocks Name: **Answer Key**

Find the area of each shaded section. Each block is 1 square unit (u^2).

1)

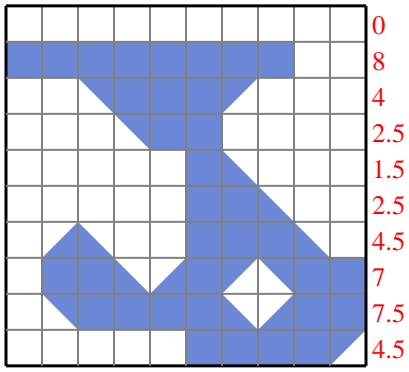

2)

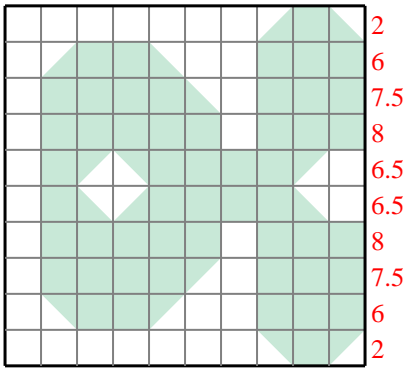

3)

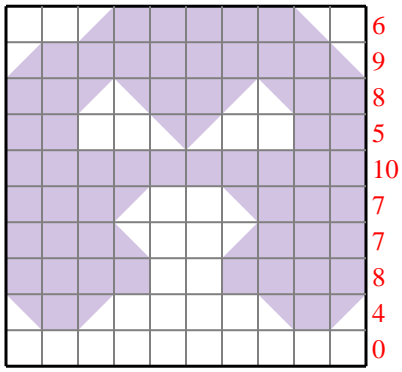

4)

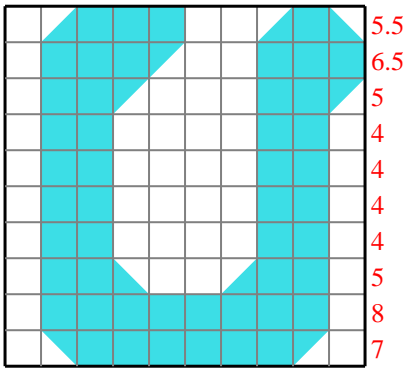

5)

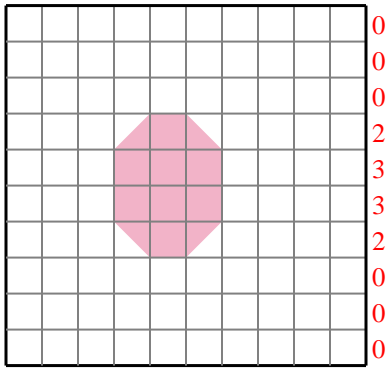

6)

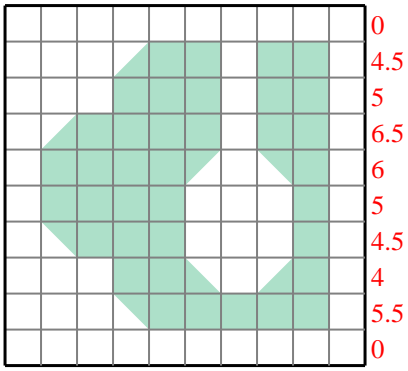

7)

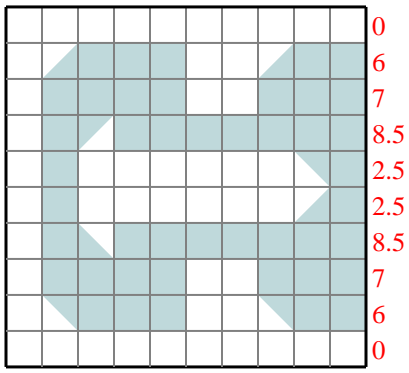

8)

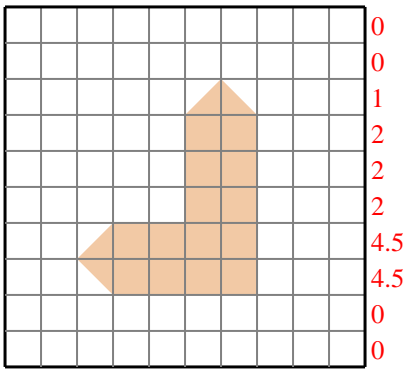

Answers

1. **42 u^2**
2. **60 u^2**
3. **64 u^2**
4. **53 u^2**
5. **10 u^2**
6. **41 u^2**
7. **48 u^2**
8. **16 u^2**

1-8	88	75	63	50	38	25	13	0